Subtracting from 9
Item 3986

Name _____

Subtract

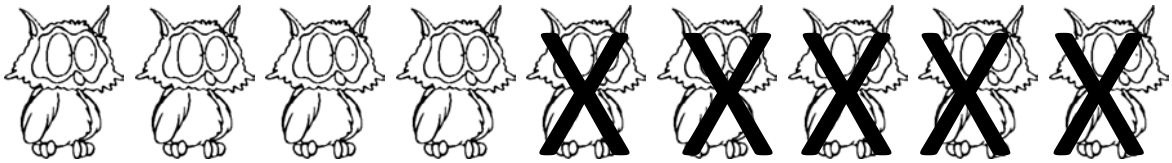

How many are left? 9 – 5 = _____

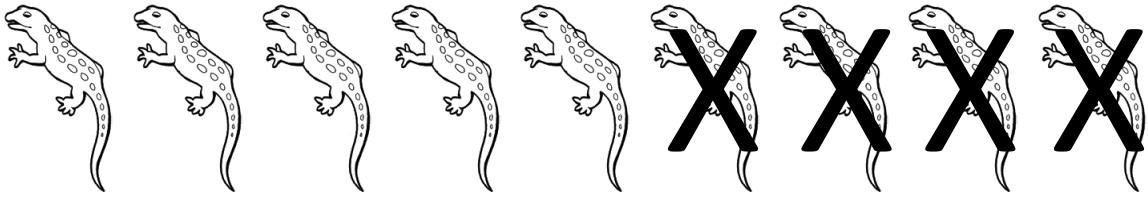

How many are left? 9 – 4 = _____

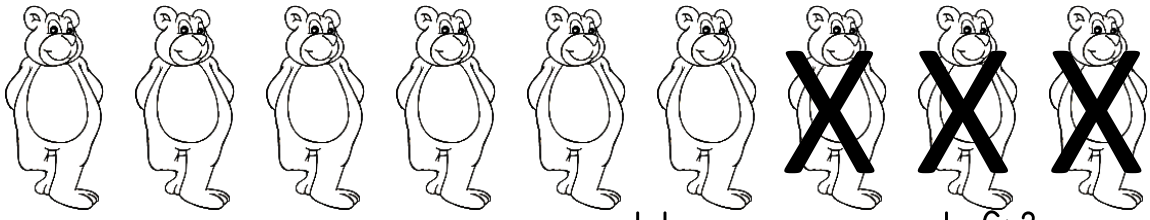

How many are left? 9 – 3 = _____

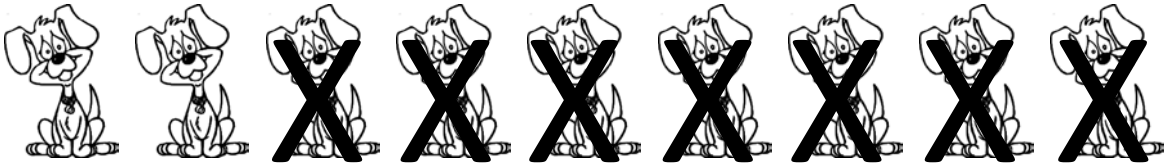

How many are left? 9 – 7 = _____

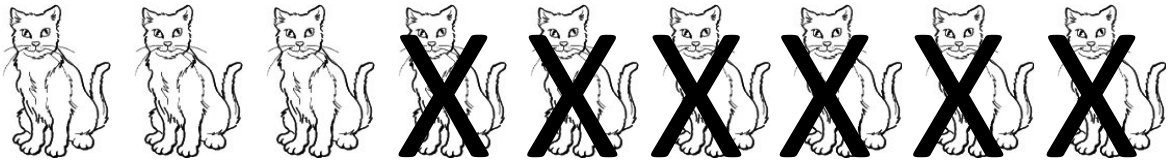

How many are left? 9 – 6 = _____

Copyright ©2009 T. Smith Publishing. All rights reserved.

Graphics ©2009 JupiterImages Corp.

Subtracting from 9 Answer Key
Item 3986

Subtract

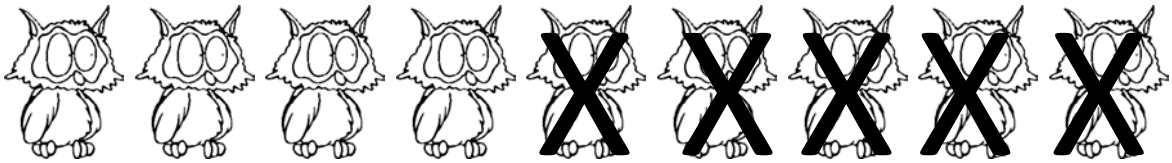

How many are left? 9 – 5 = 4

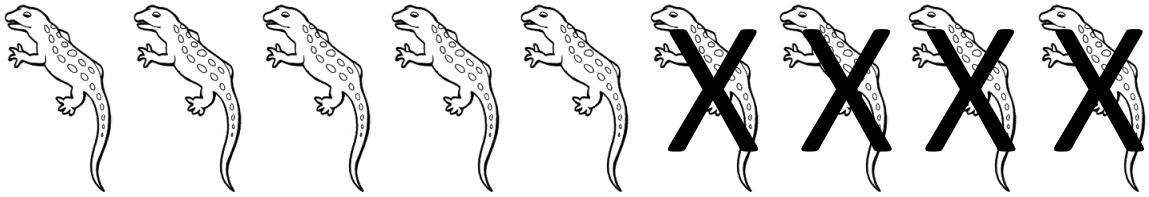

How many are left? 9 – 4 = 5

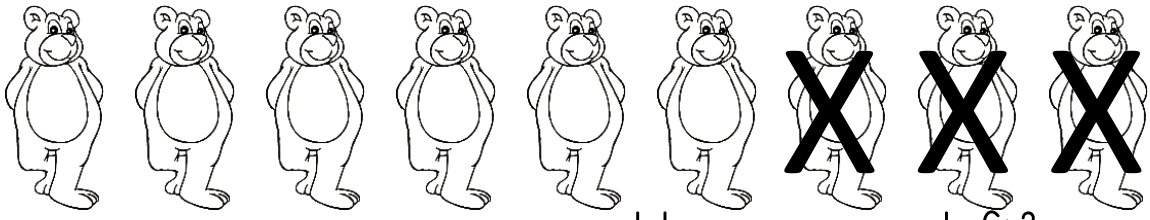

How many are left? 9 – 3 = 6

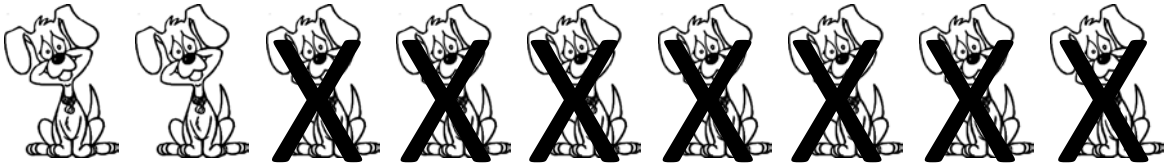

How many are left? 9 – 7 = 2

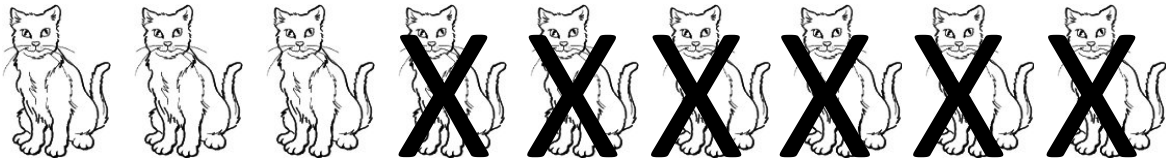

How many are left? 9 – 6 = 3

Copyright ©2009 T. Smith Publishing. All rights reserved.

Graphics ©2009 JupiterImages Corp.