Largest and Smallest Numbers
Worksheet 4
Item 3202

Name _____

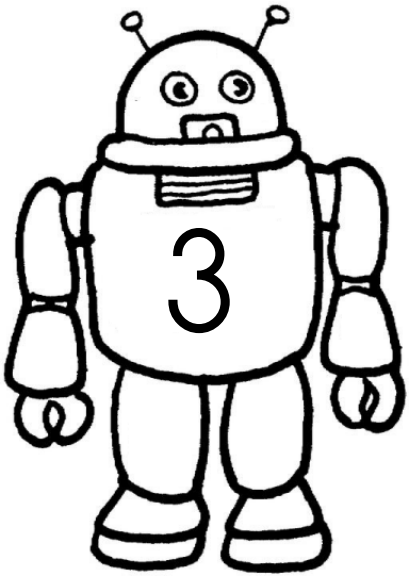

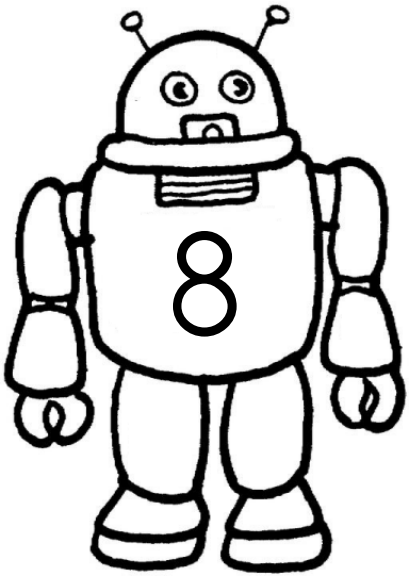

Color the robot that has the largest number.

_____ _____

Write the smallest number. _____ Write the largest number. _____

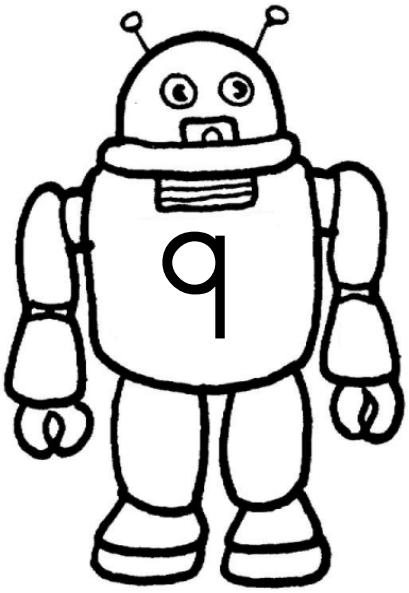

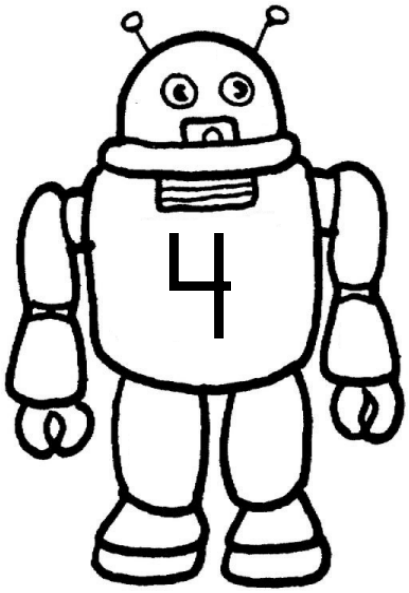

Color the robot that has the smallest number.

_____ _____

Write the smallest number. _____ Write the largest number. _____

Skills: comparing two numbers within 10, fine motor skills, and following directions.

Copyright © 2011 T. Smith Publishing

Graphics © 2011 JupiterImages Corp.

Largest and Smallest Numbers
Worksheet 4
Item 3202

Name _____

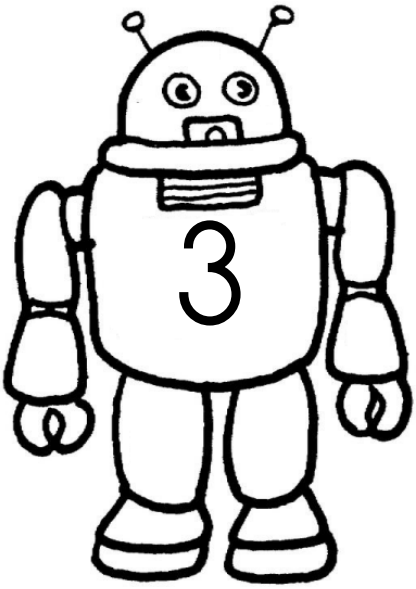

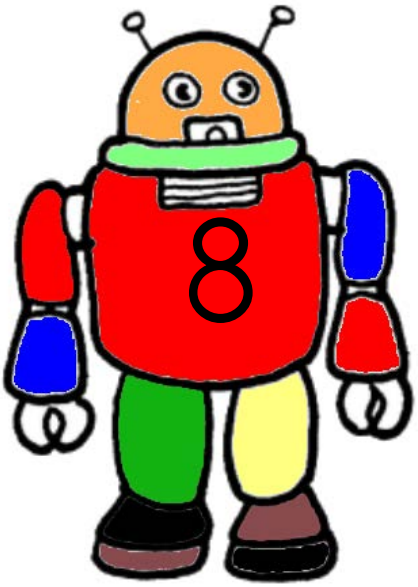

Color the robot that has the largest number.

Write the smallest number. 3

Write the largest number. 8

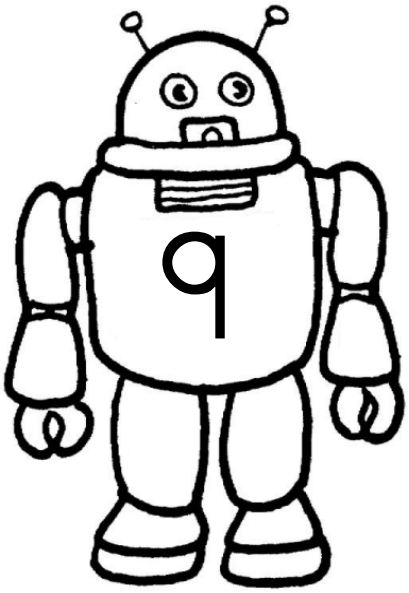

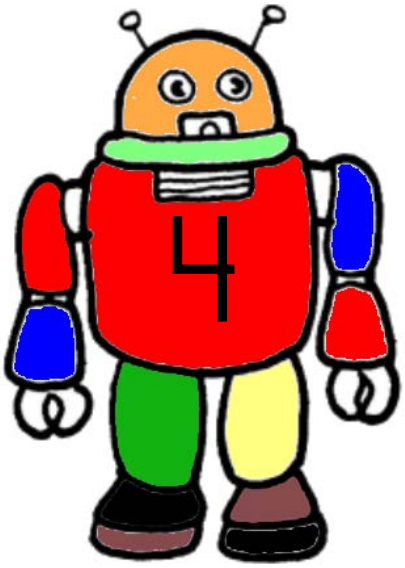

Color the robot that has the smallest number.

Write the smallest number. 4

Write the largest number. 9

Skills: comparing two numbers within 10, fine motor skills, and following directions.

Copyright © 2011 T. Smith Publishing

Graphics © 2011 JupiterImages Corp.