Draw the Time
Worksheet 8
Item 6215

Name _____

Draw the Time

Worksheet 8

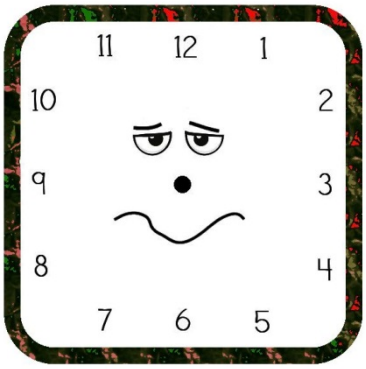

Draw hands on each clock face to reflect the proper time.

5:55

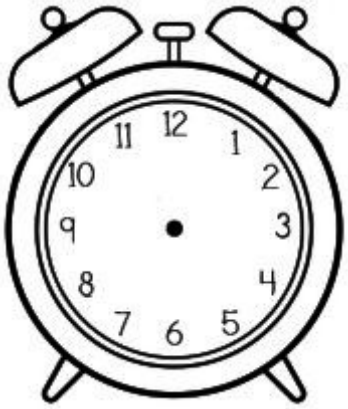

11:15

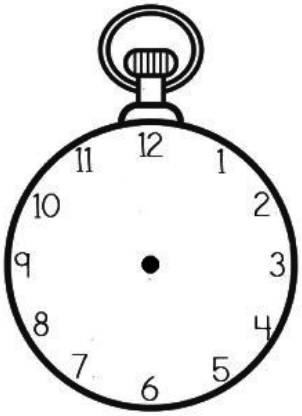

12:05

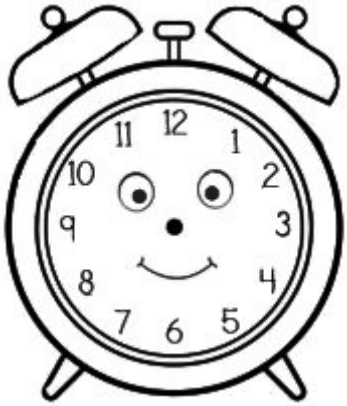

6:40

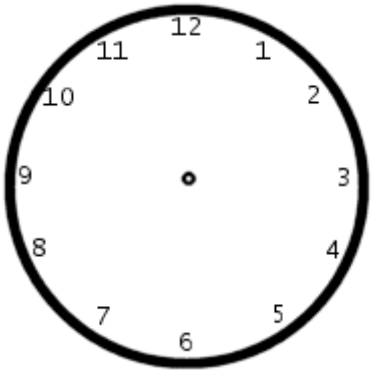

7:35

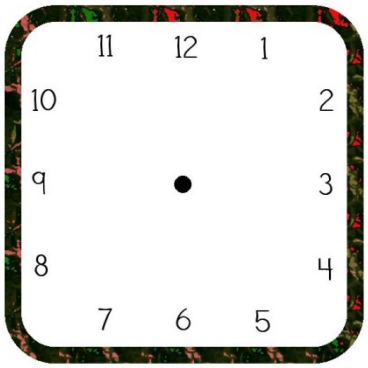

8:10

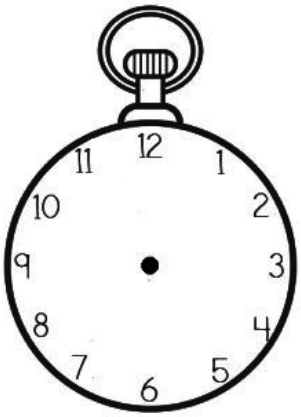

1:20

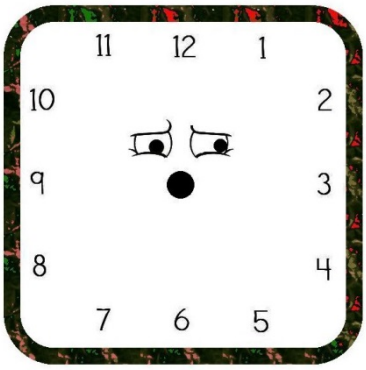

9:30

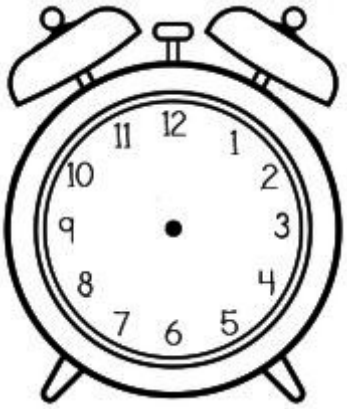

5:00

Skill: showing time on an analog clock at five-minute intervals.

Copyright © 2019 T. Smith Publishing.

Graphics © 2019 BigStock