Draw the Time
Worksheet 5
Item 6212

Name _____

Draw the Time

Worksheet 5

Draw hands on each clock face to reflect the proper time.

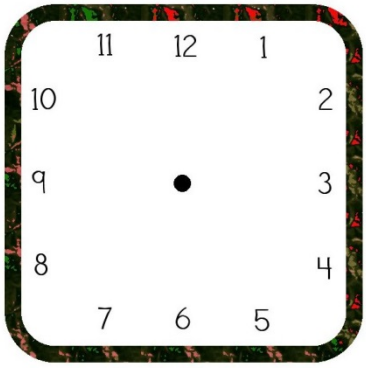

4:30

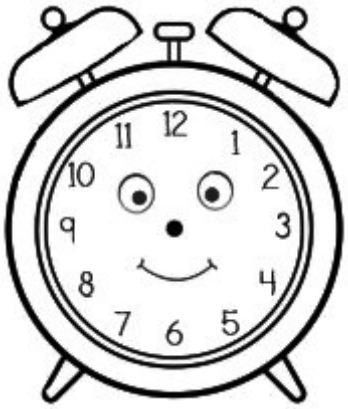

7:30

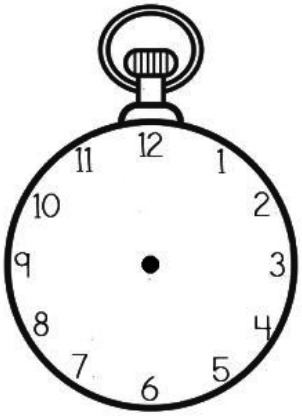

12:00

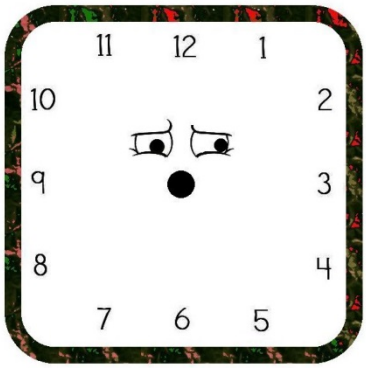

8:00

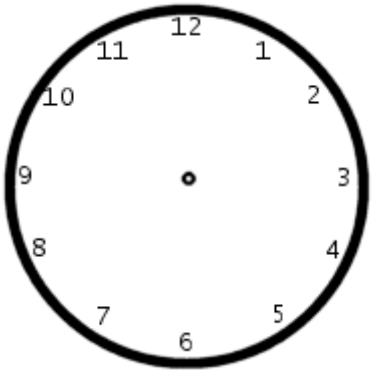

3:00

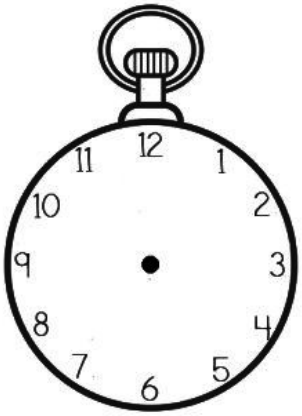

10:30

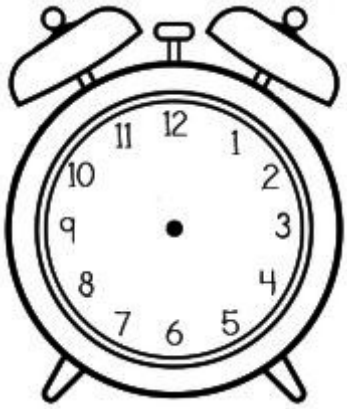

11:30

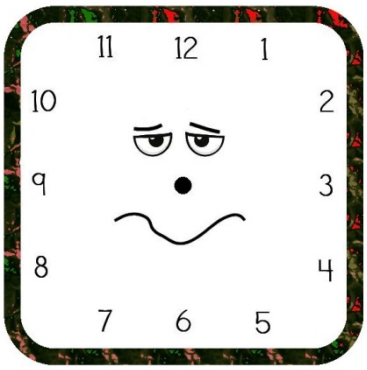

5:00

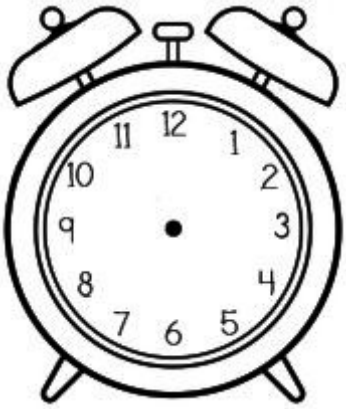

9:00

Skill: showing time on an analog clock at the hour and half hour.

Copyright © 2019 T. Smith Publishing.

https://www.tlsbooks.com

Graphics © 2019 BigStock