Draw the Time
Worksheet 21
Item 6228

Name _____

Draw the Time

Worksheet 21

Draw hands on each clock face to reflect the proper time.

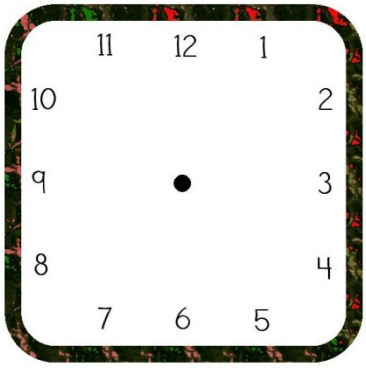

1:50

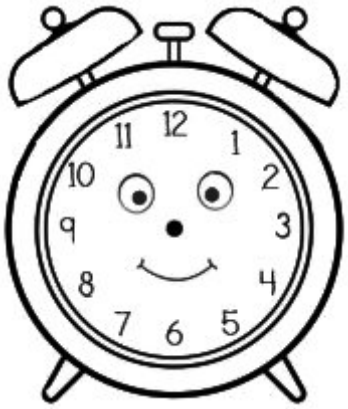

8:25

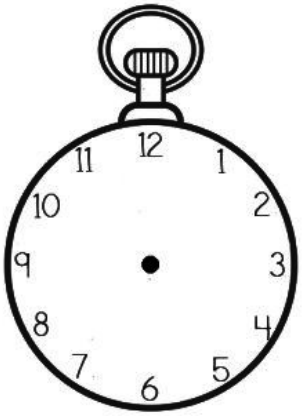

4:20

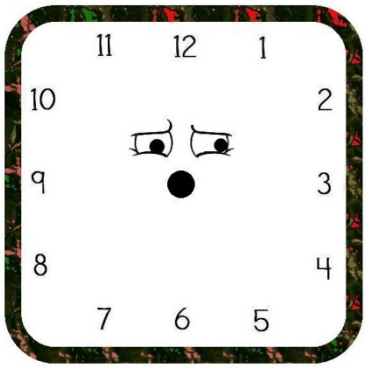

3:50

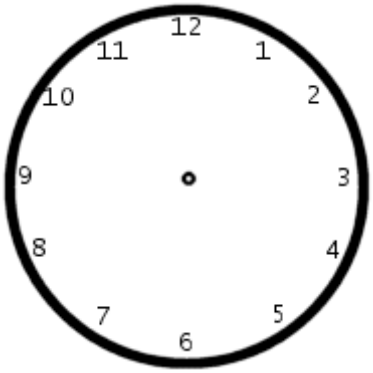

9:55

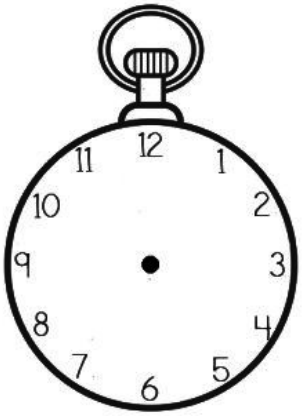

9:25

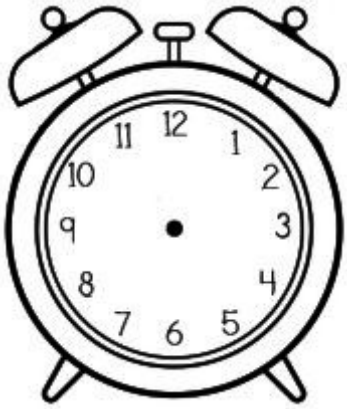

10:15

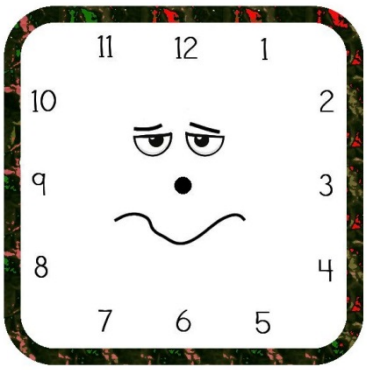

3:45

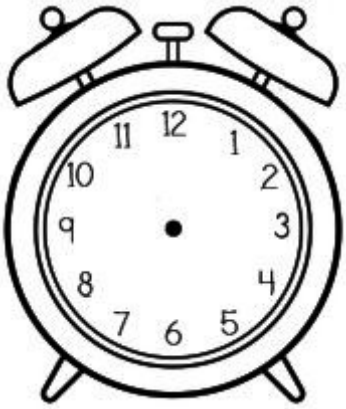

12:30

Skill: showing time on an analog clock at five-minute intervals.

Copyright © 2019 T. Smith Publishing.

Graphics © 2019 BigStock