Draw the Time
Worksheet 20
Item 6227

Name _____

Draw the Time

Worksheet 20

Draw hands on each clock face to reflect the proper time.

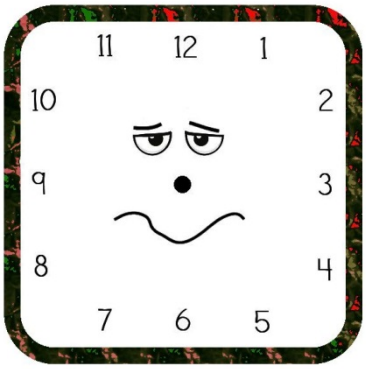

11:40

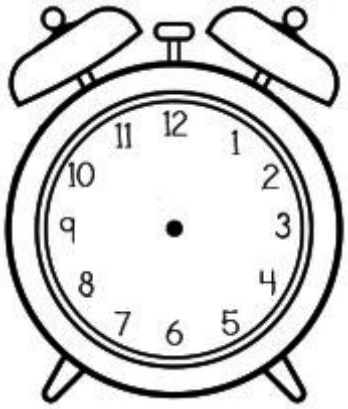

8:20

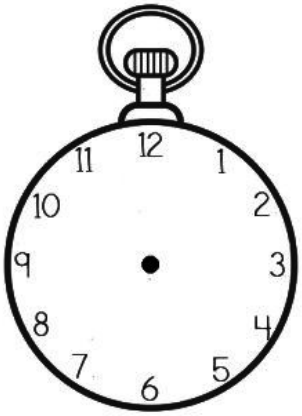

2:55

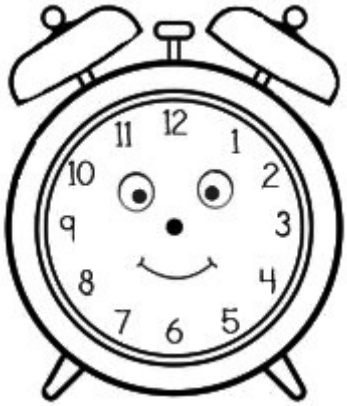

9:10

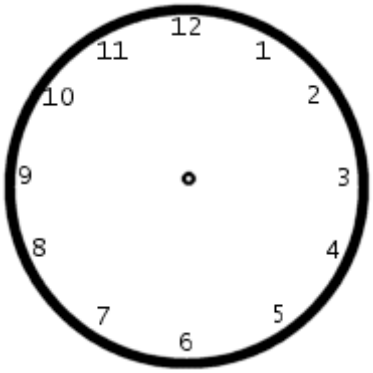

3:40

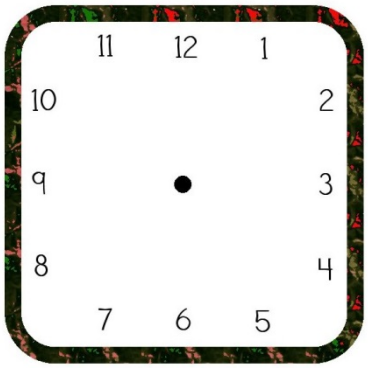

2:50

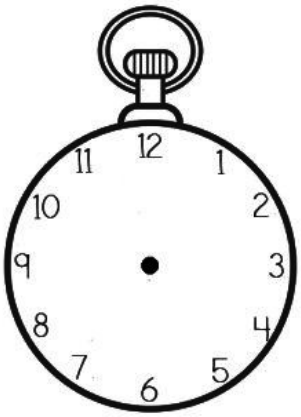

3:35

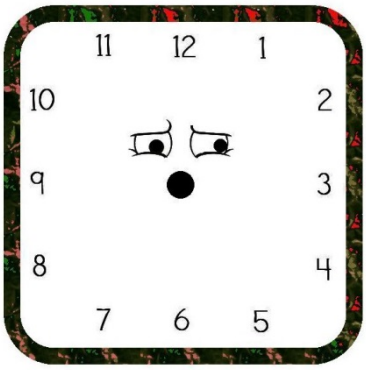

9:50

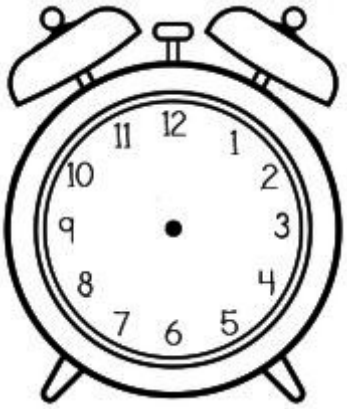

8:35

Skill: showing time on an analog clock at five-minute intervals.

Copyright © 2019 T. Smith Publishing.

https://www.tlsbooks.com

Graphics © 2019 BigStock