Draw the Time
Worksheet 19
Item 6226

Name _____

Draw the Time

Worksheet 19

Draw hands on each clock face to reflect the proper time.

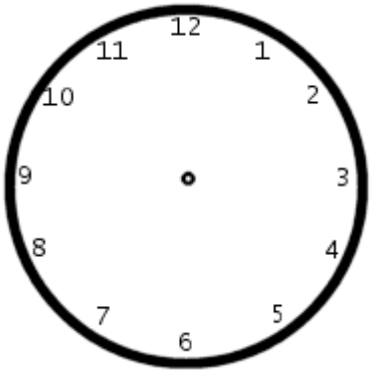

6:55

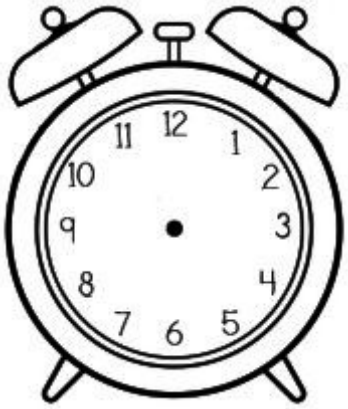

1:35

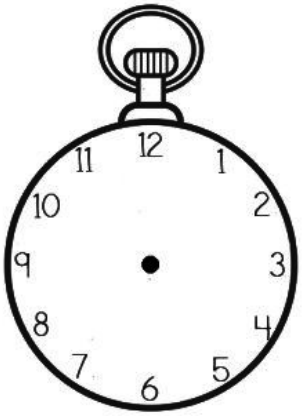

5:10

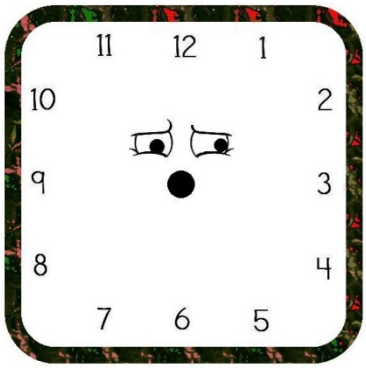

10:40

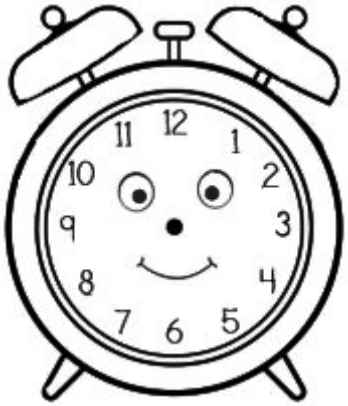

4:10

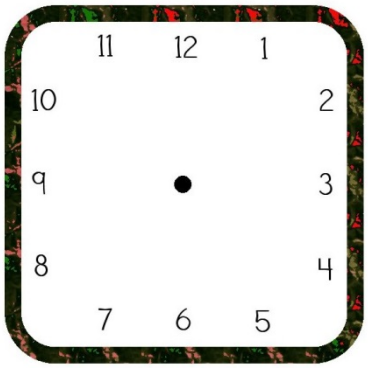

10:05

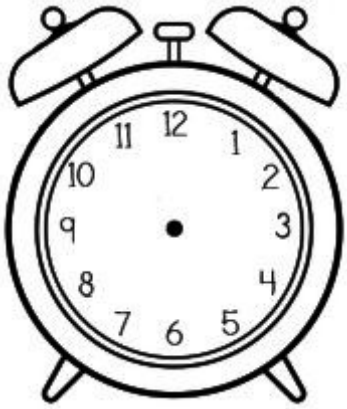

9:05

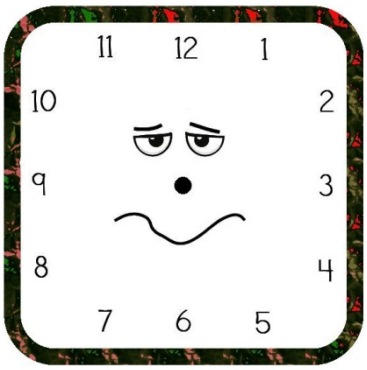

7:25

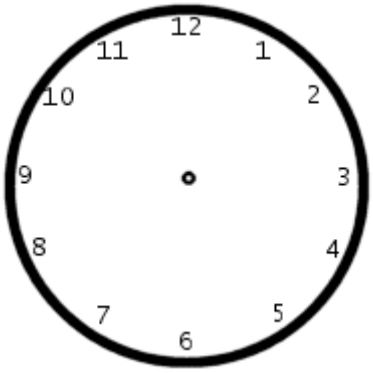

9:45

Skill: showing time on an analog clock at five-minute intervals.

Copyright © 2019 T. Smith Publishing.

https://www.tlsbooks.com

Graphics © 2019 BigStock