Draw the Time
Worksheet 17
Item 6224

Name _____

Draw the Time

Worksheet 17

Draw hands on each clock face to reflect the proper time.

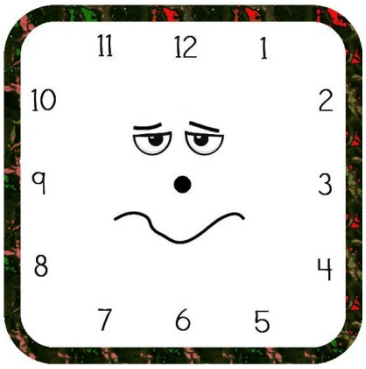

12:20

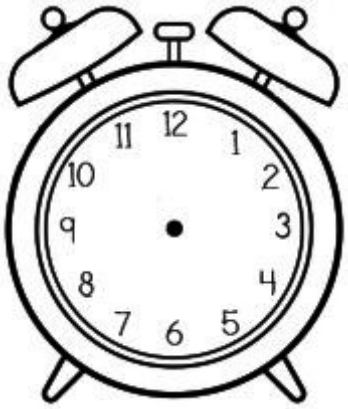

7:55

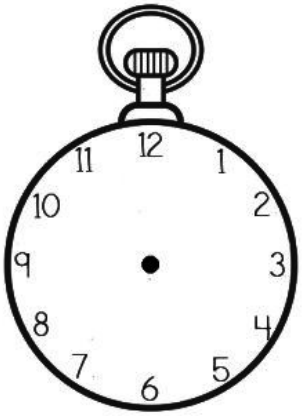

2:25

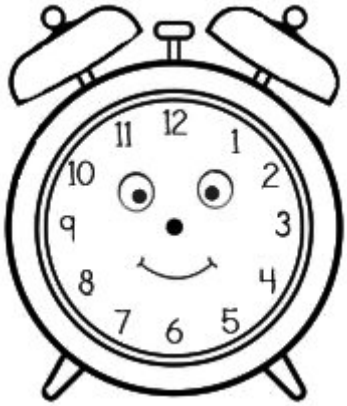

6:40

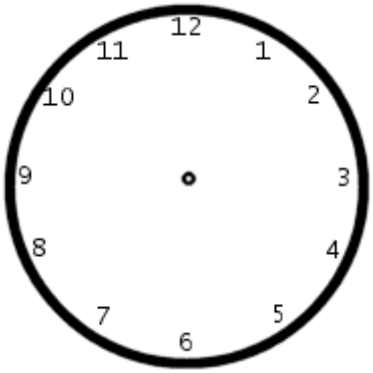

4:40

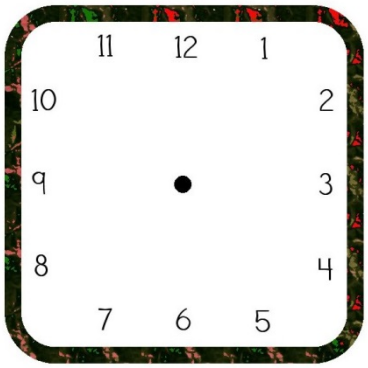

11:50

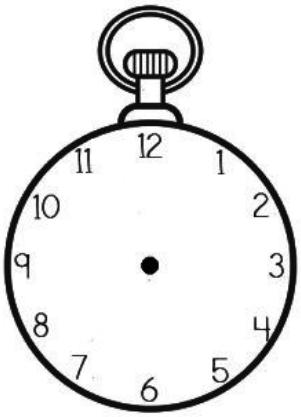

2:05

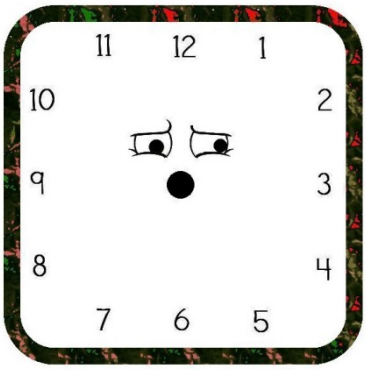

7:10

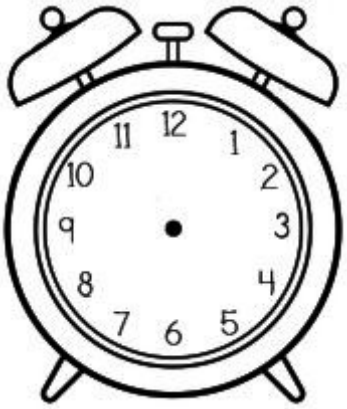

9:35

Skill: showing time on an analog clock at five-minute intervals.

Copyright © 2019 T. Smith Publishing.

https://www.tlsbooks.com

Graphics © 2019 BigStock