Draw the Time
Worksheet 16
Item 6223

Name _____

Draw the Time

Worksheet 16

Draw hands on each clock face to reflect the proper time.

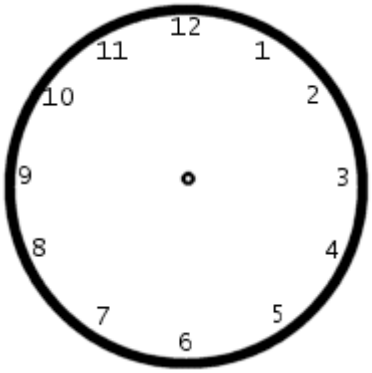

4:35

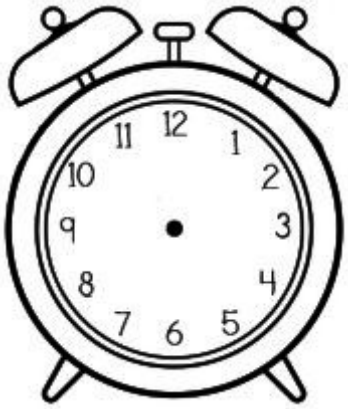

10:50

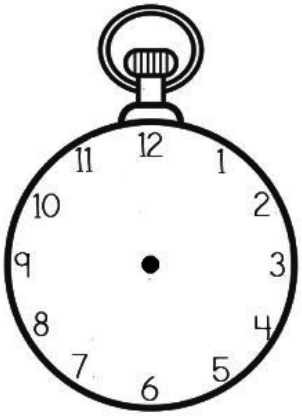

12:55

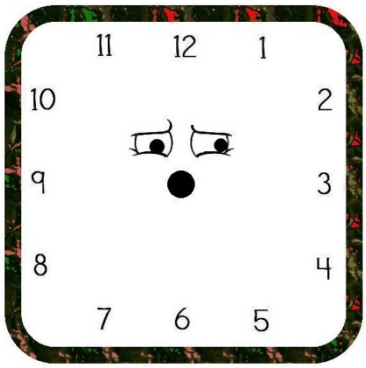

6:45

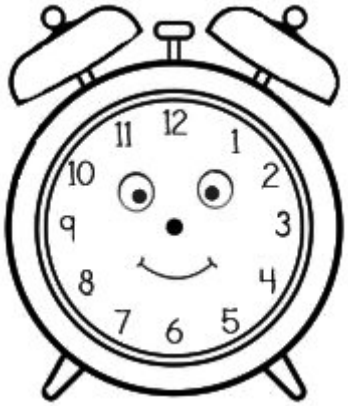

8:05

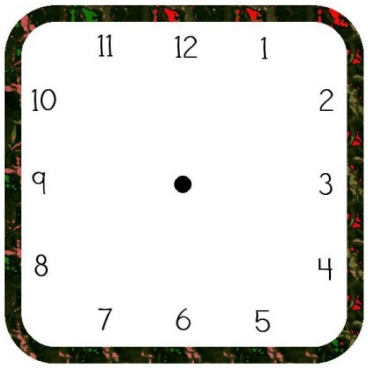

11:25

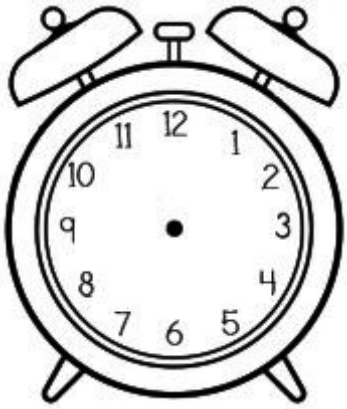

6:00

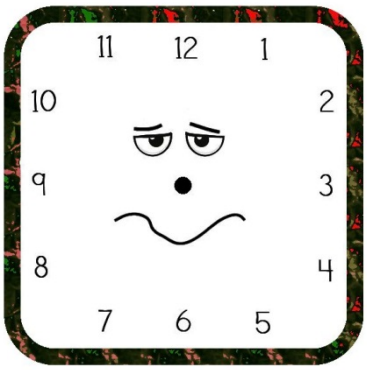

5:20

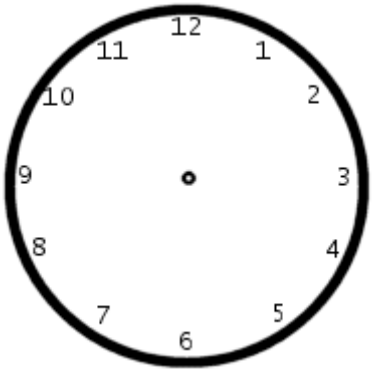

2:30

Skill: showing time on an analog clock at five-minute intervals.

Copyright © 2019 T. Smith Publishing.

https://www.tlsbooks.com

Graphics © 2019 BigStock