Draw the Time
Worksheet 14
Item 6221

Name _____

Draw the Time

Worksheet 14

Draw hands on each clock face to reflect the proper time.

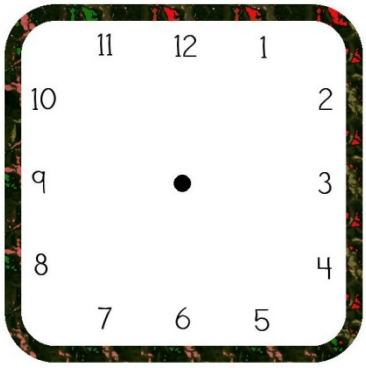

4:15

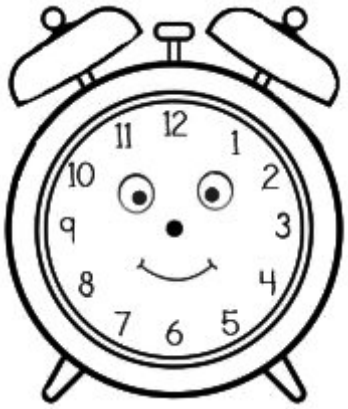

10:10

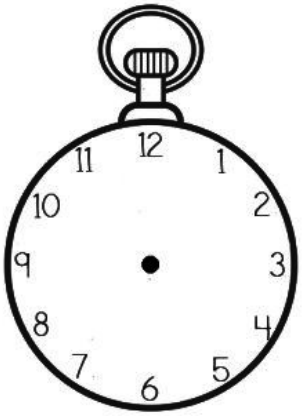

3:20

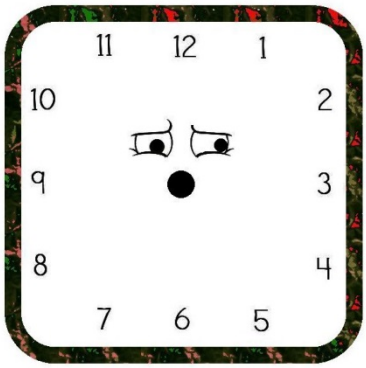

12:25

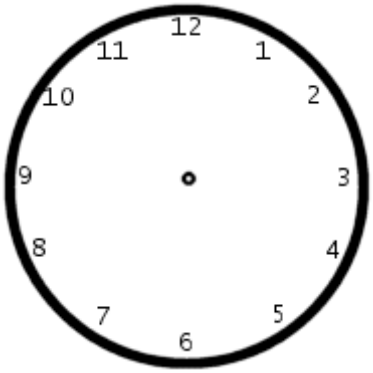

7:05

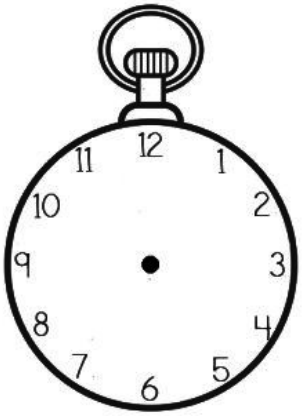

5:40

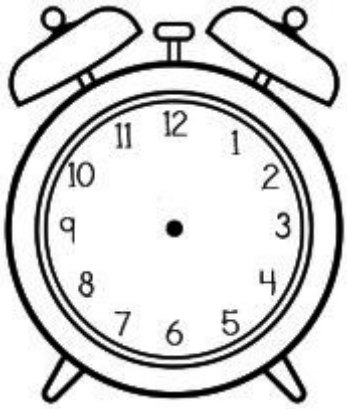

10:35

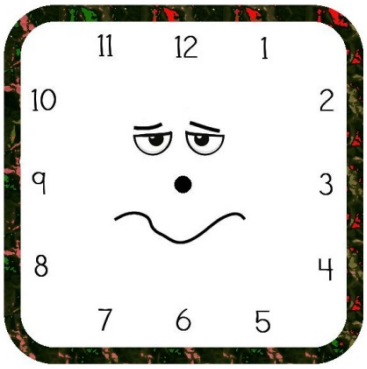

2:30

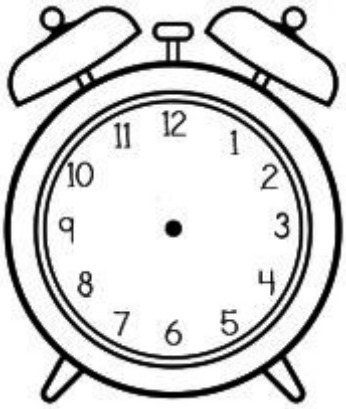

11:00

Skill: showing time on an analog clock at five-minute intervals.

Copyright © 2019 T. Smith Publishing.

https://www.tlsbooks.com

Graphics © 2019 BigStock