Draw the Time
Worksheet 13
Item 6220

Name _____

Draw the Time

Worksheet 13

Draw hands on each clock face to reflect the proper time.

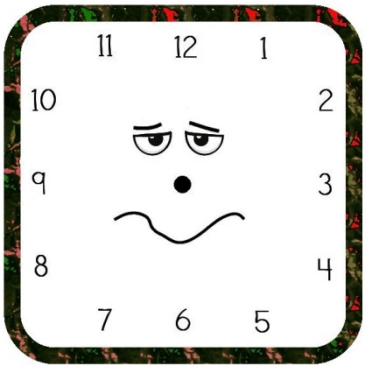

5:30

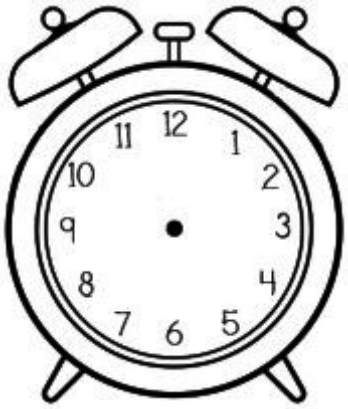

11:10

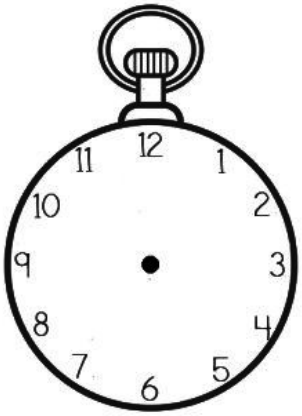

1:25

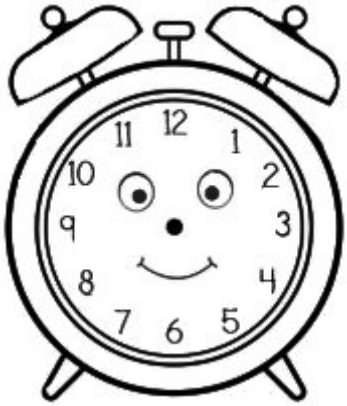

2.20

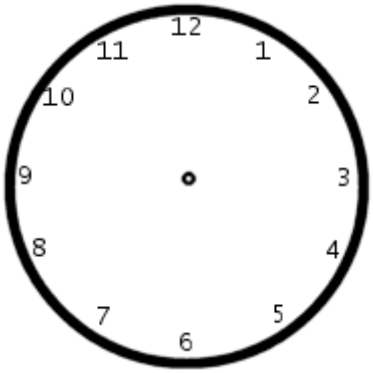

8:40

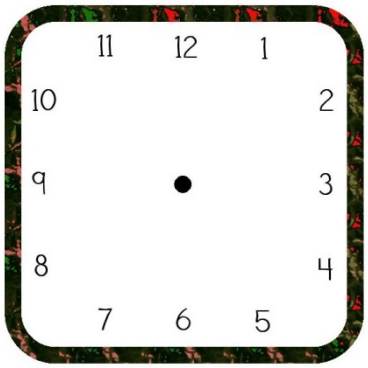

4:25

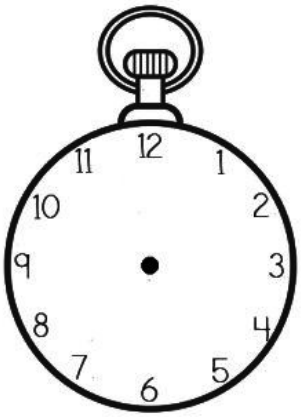

6:50

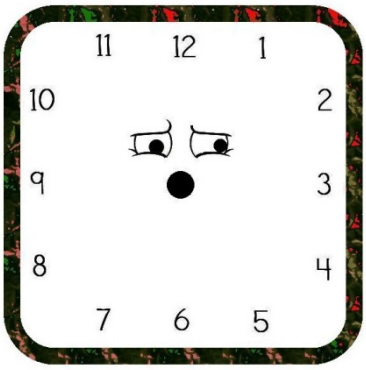

12:35

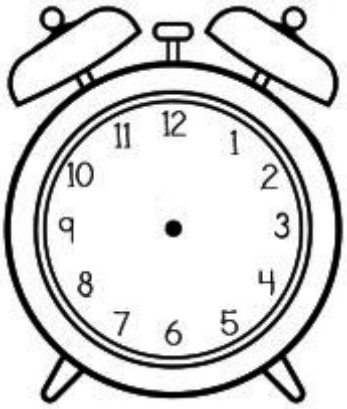

3:00

Skill: showing time on an analog clock at five-minute intervals.

Copyright © 2019 T. Smith Publishing.

https://www.tlsbooks.com

Graphics © 2019 BigStock