Draw the Time
Worksheet 12
Item 6219

Name _____

Draw the Time

Worksheet 12

Draw hands on each clock face to reflect the proper time.

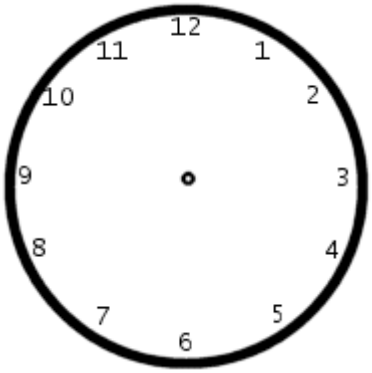

11:55

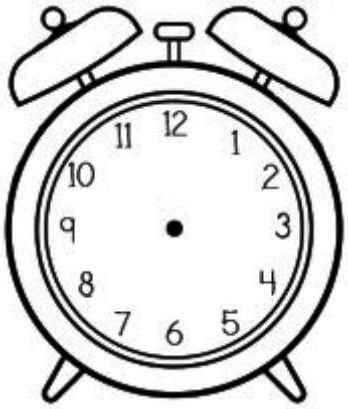

6:20

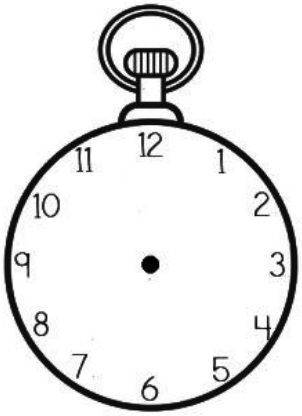

2:00

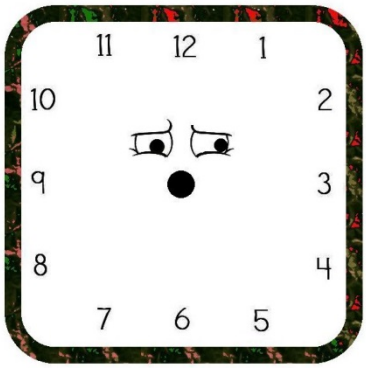

5:35

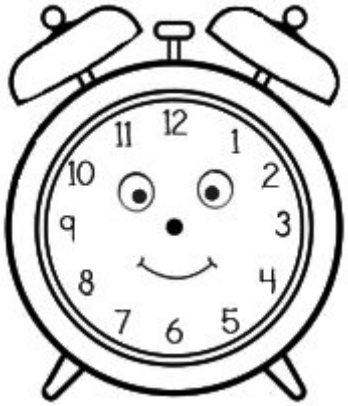

3:05

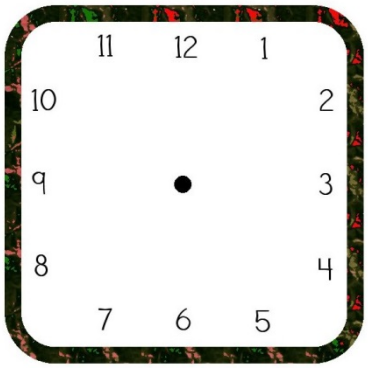

9:30

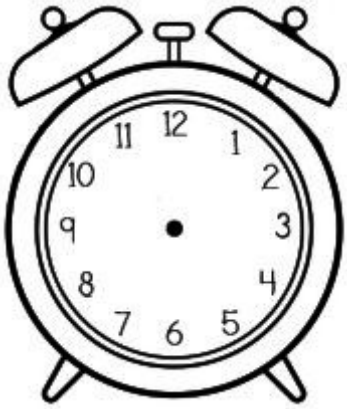

10:25

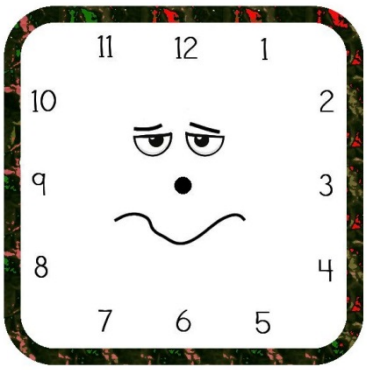

1:10

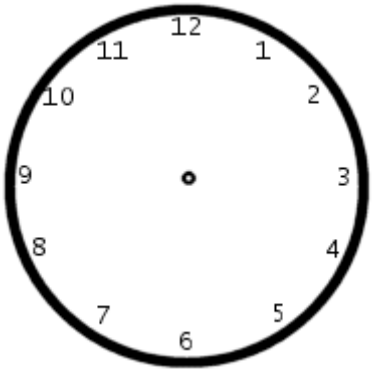

7:50

Skill: showing time on an analog clock at five-minute intervals.

Copyright © 2019 T. Smith Publishing.

https://www.tlsbooks.com

Graphics © 2019 BigStock