Count, Color, and Add Dogs
Worksheet 1
Item 3088-1

Name _____

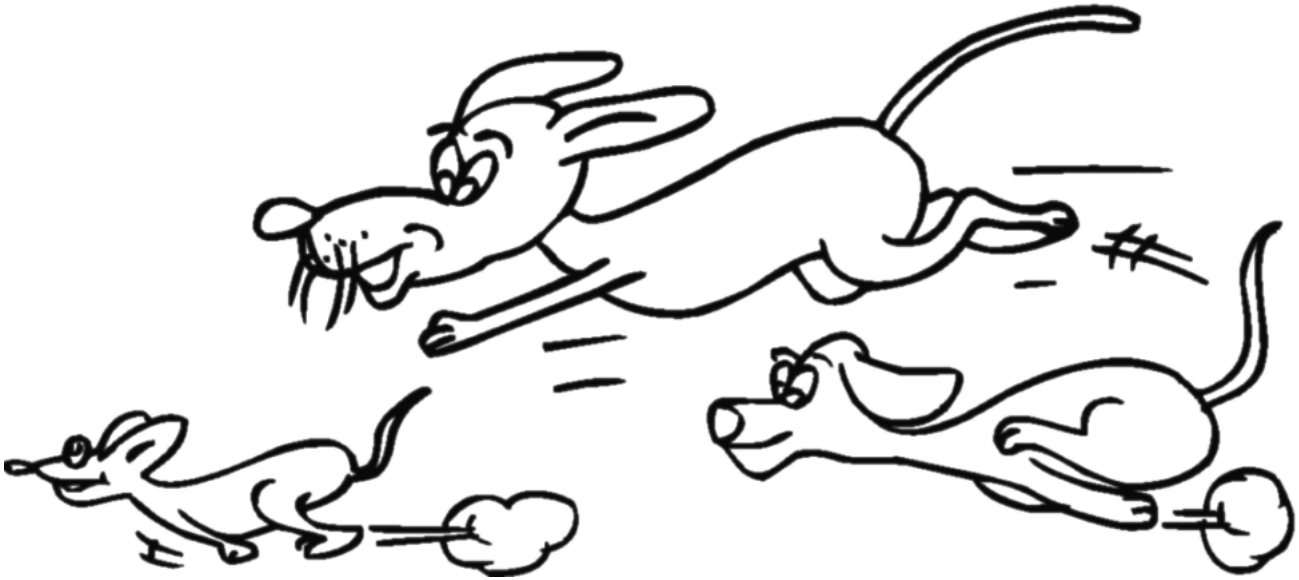

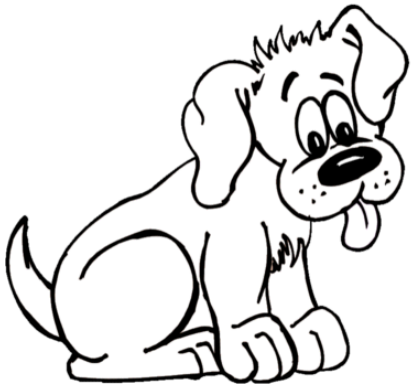

How many dogs are running? _____

How many dogs are sitting? _____

3 + 1 = ☐

Copyright © 2008 T. Smith Publishing.

Graphics © 2008 JupiterImages Corp.

Count, Color, and Add Dogs
Worksheet 2
Item 3088-2

Name _____

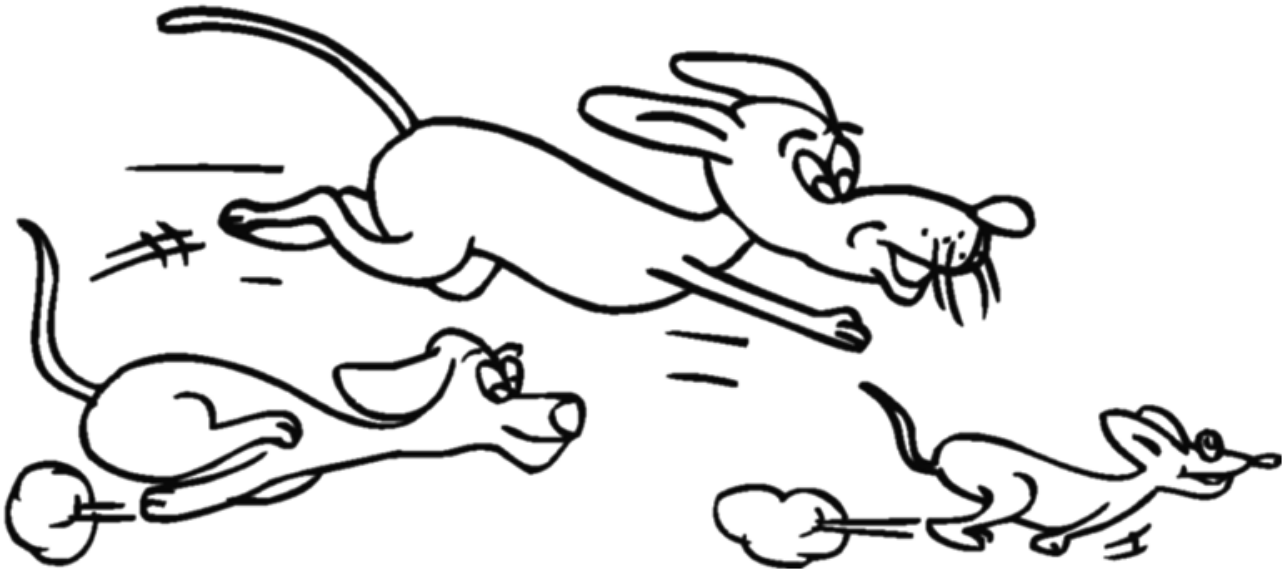

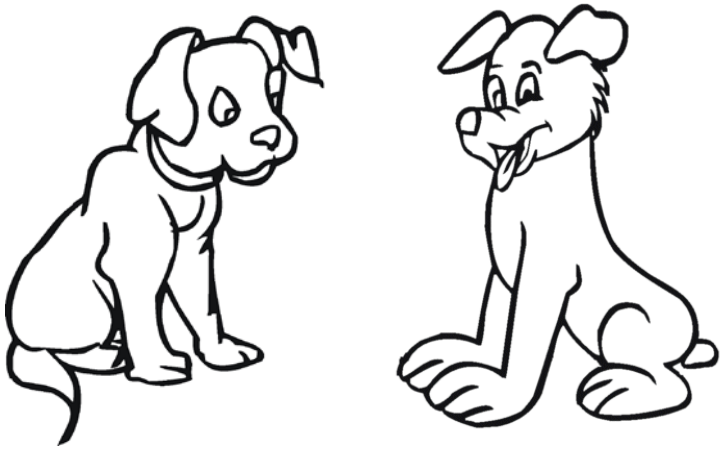

How many dogs are running? _____

How many dogs are sitting? _____

$$3 + 2 = \square$$

Copyright © 2008 T. Smith Publishing.

Graphics © 2008 JupiterImages Corp.

Count, Color, and Add Dogs
Worksheet 3
Item 3088-3

Name _____

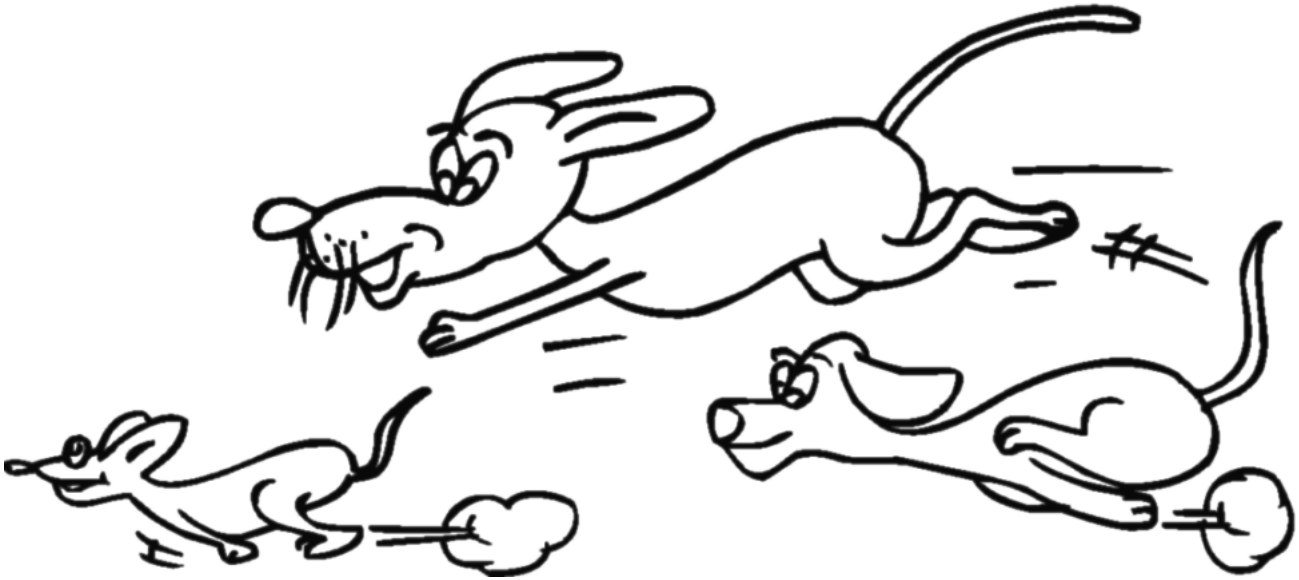

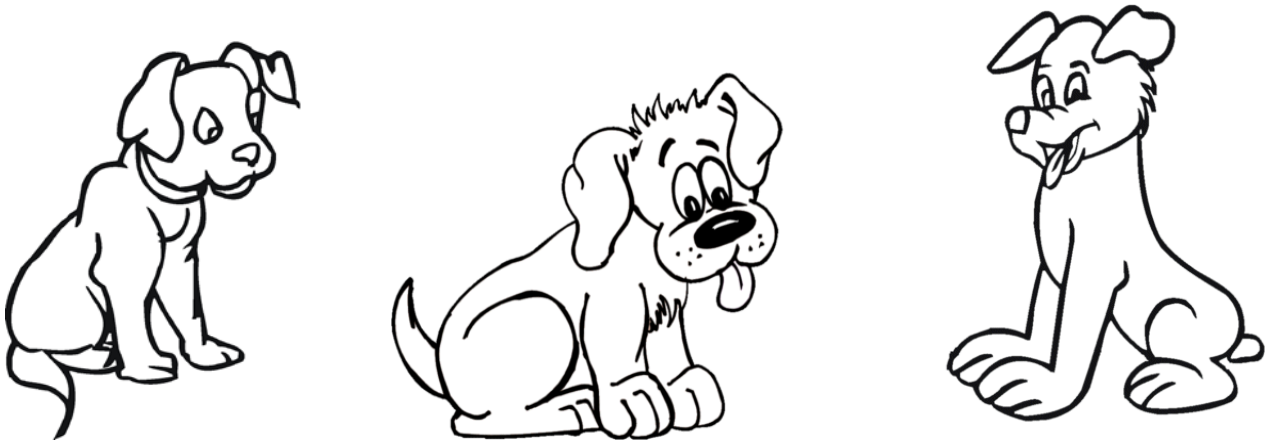

How many dogs are running? _____

How many dogs are sitting? _____

$$3 + 3 = \square$$

Copyright © 2008 T. Smith Publishing.

Graphics © 2008 JupiterImages Corp.

Count, Color, and Add Dogs
Worksheet 4
Item 3088-4

Name _____

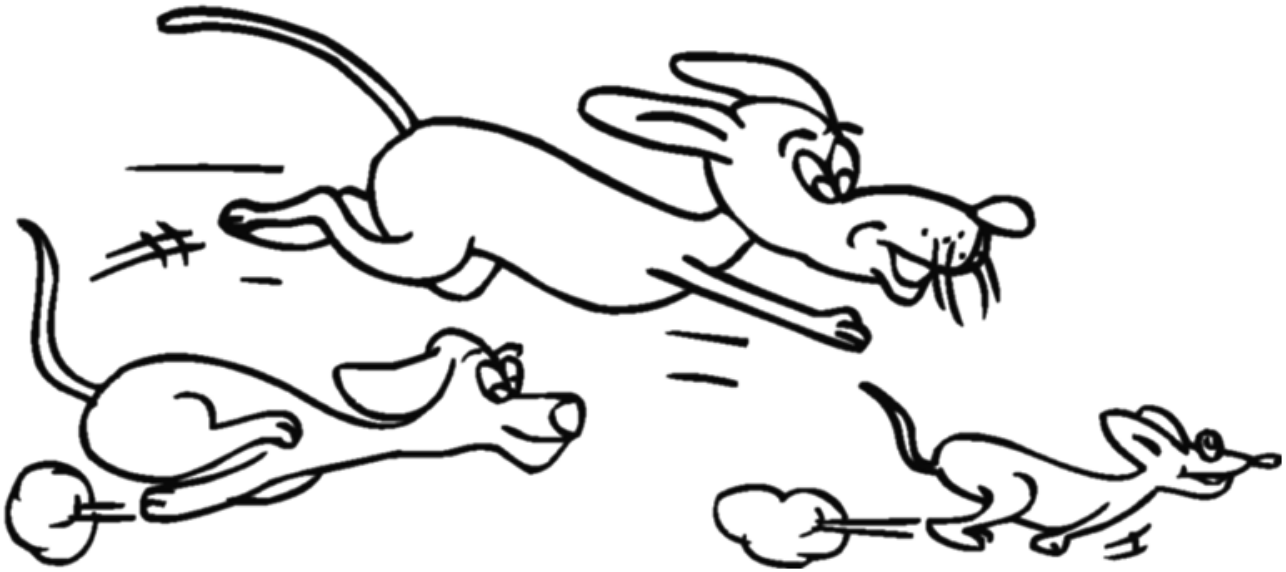

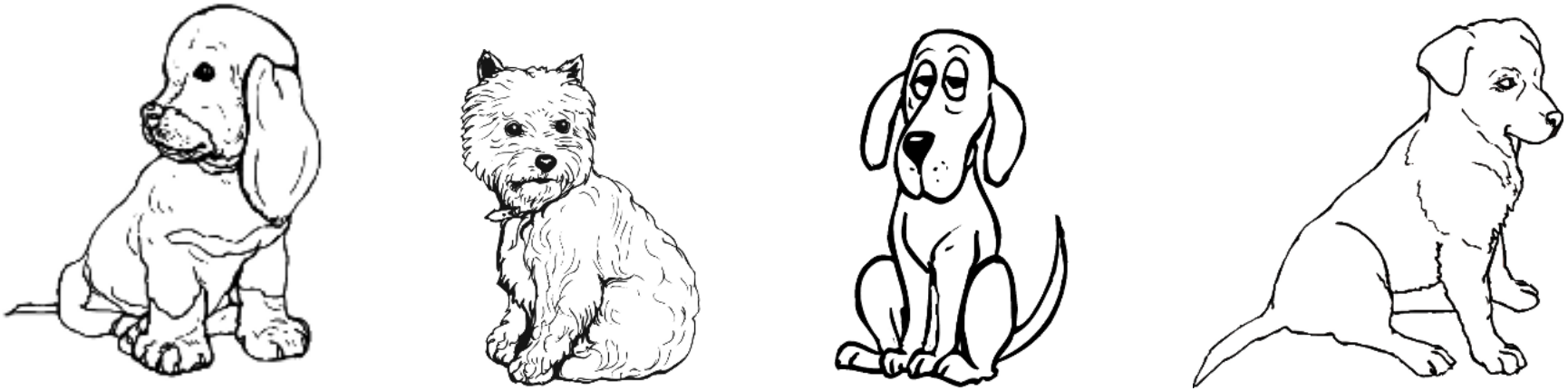

How many dogs are running? _____

How many dogs are sitting? _____

$$3 + 4 = \square$$

Copyright © 2008 T. Smith Publishing.

Graphics © 2008 JupiterImages Corp.

Count, Color, and Add Dogs
Worksheet 5
Item 3088-5

Name _____

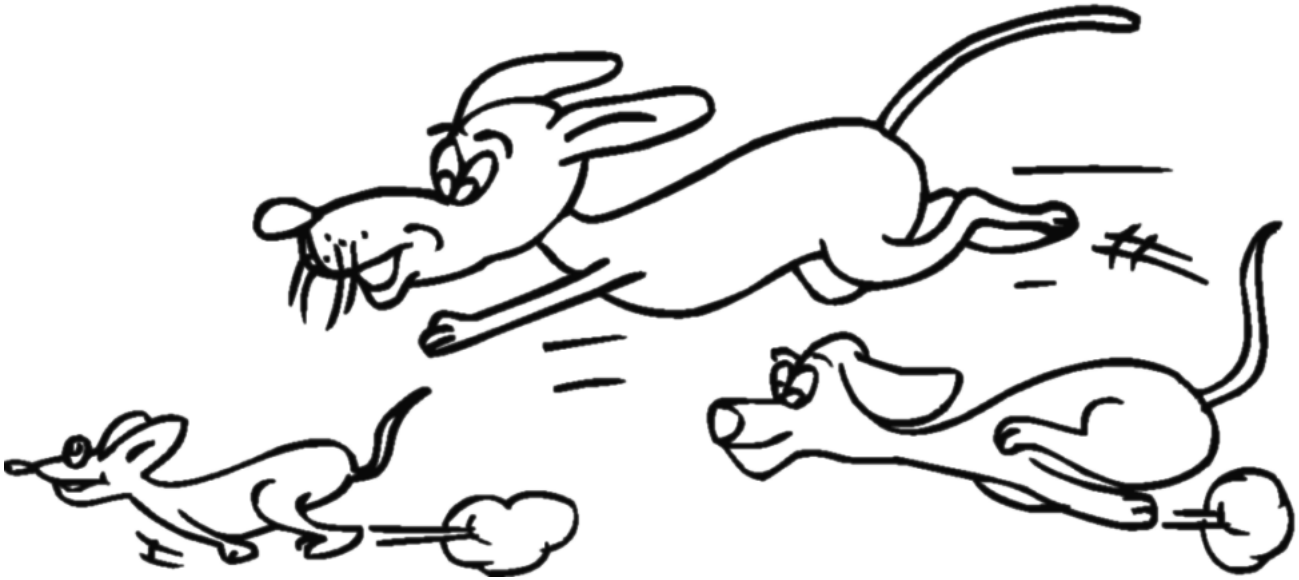

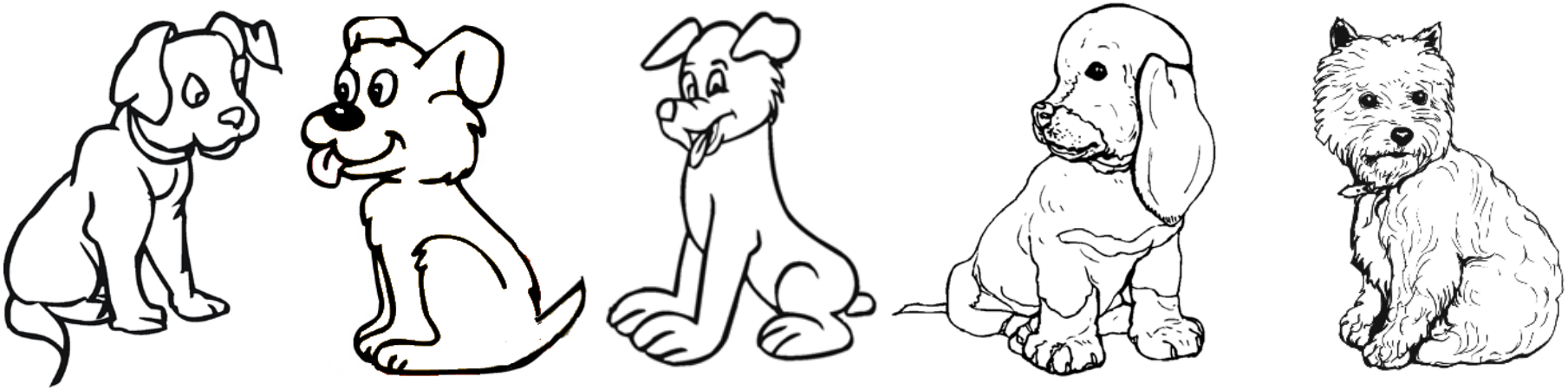

How many dogs are running? _____

How many dogs are sitting? _____

$$3 + 5 = \square$$

Copyright © 2008 T. Smith Publishing.

www.tlsbooks.com

Graphics © 2008 JupiterImages Corp.

Count, Color, and Add Dogs
Worksheet 6
Item 3088-6

Name _____

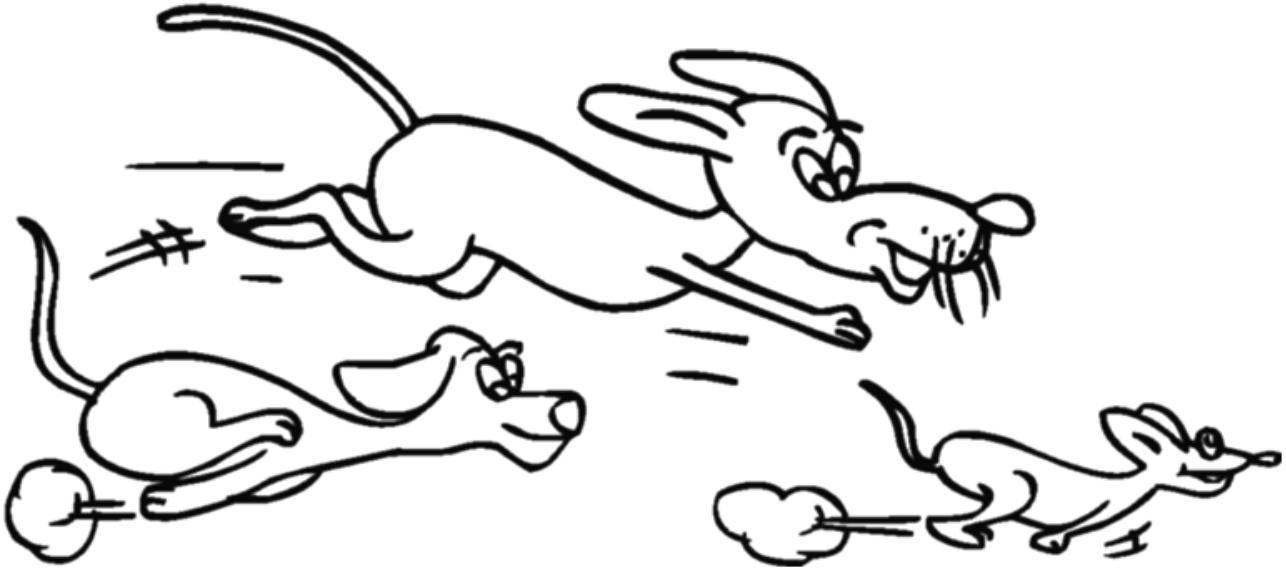

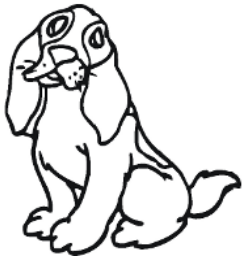

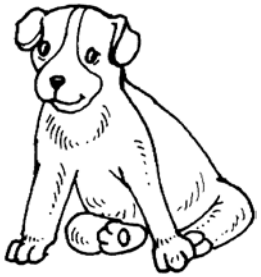

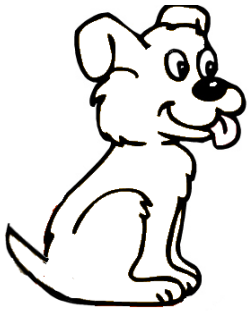

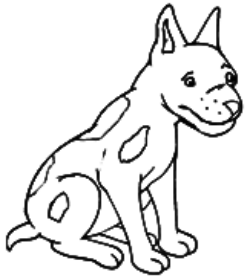

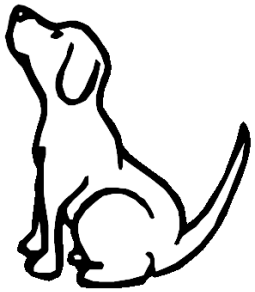

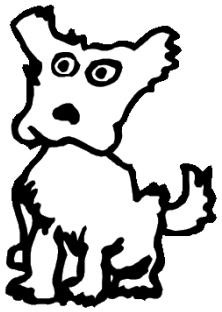

How many dogs are running? _____

How many dogs are sitting? _____

$$3 + 6 = \square$$

Copyright © 2008 T. Smith Publishing.

Graphics © 2008 JupiterImages Corp.

Count, Color, and Add Dogs
Worksheet 7
Item 3088-7

Name _____

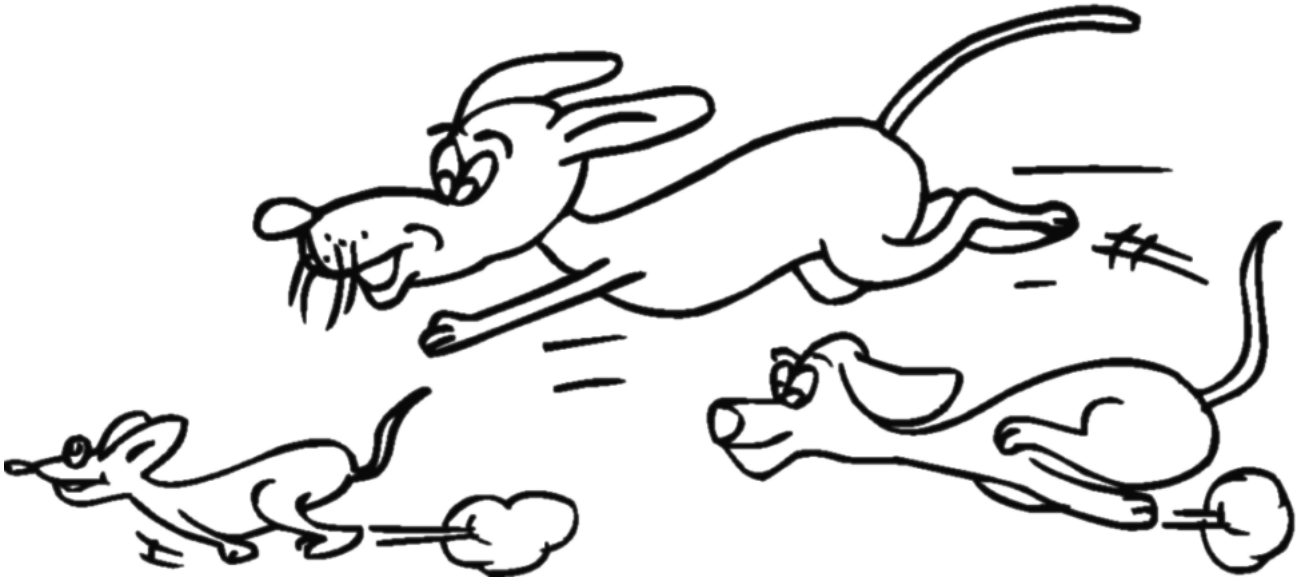

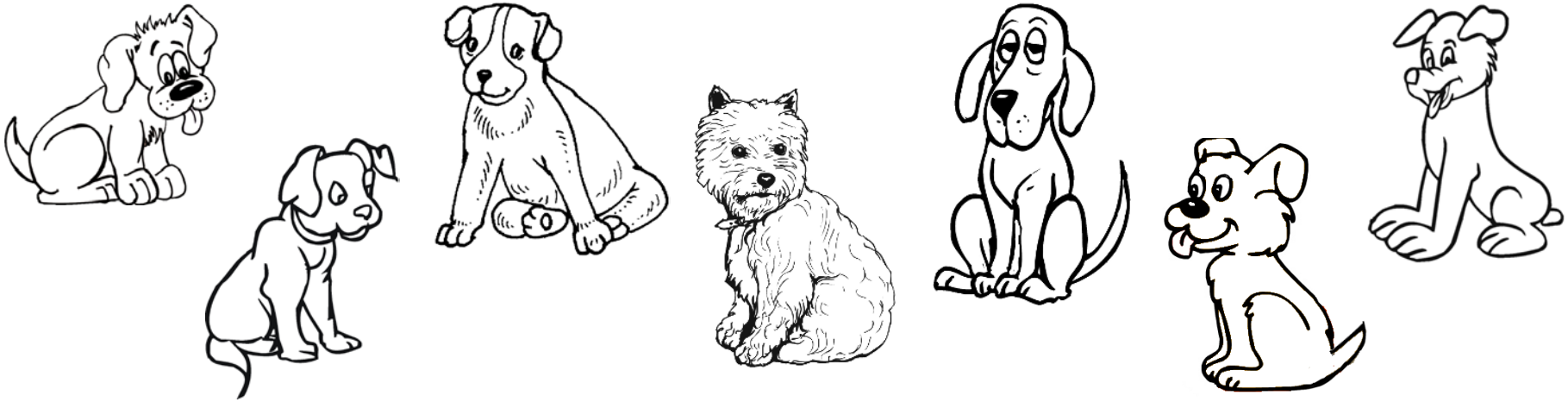

How many dogs are running? _____

How many dogs are sitting? _____

$$3 + 7 = \square$$

Copyright © 2008 T. Smith Publishing.

Graphics © 2008 JupiterImages Corp.