Name _____

Beginning Fractions

Worksheet 3

Write the fraction that tells what portion is shaded.

1. 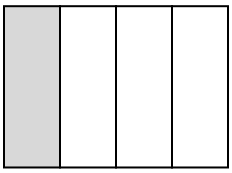

_____

2. 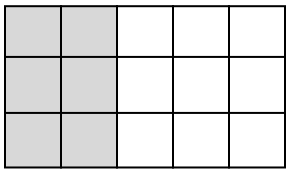

_____

3. 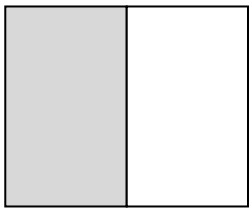

_____

4. 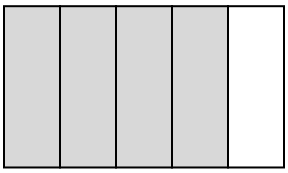

_____

5. 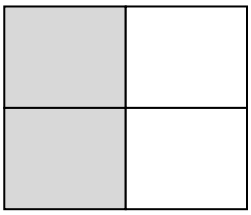

_____

6. 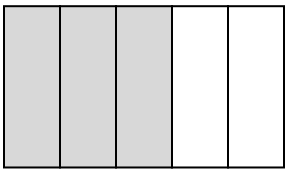

_____

7. 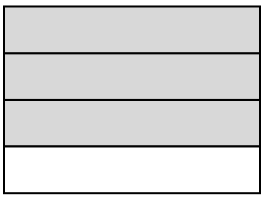

_____

8. 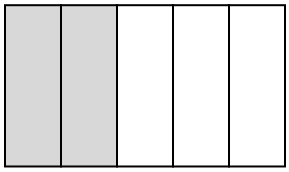

_____

9. 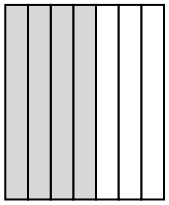

_____

10. 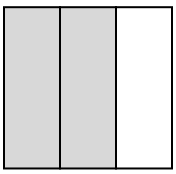

_____

11. 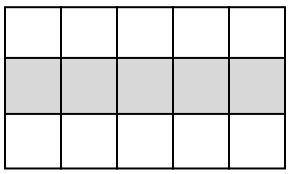

_____

12. 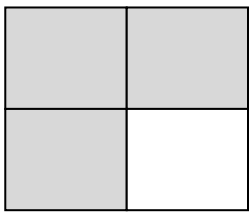

_____

Copyright ©2010 T. Smith Publishing. All rights reserved.

Beginning Fractions

Worksheet 3

Write the fraction that tells what portion is shaded.

1. 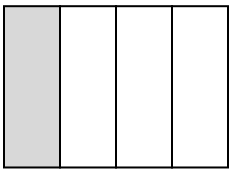

$\frac{1}{4}$

2. 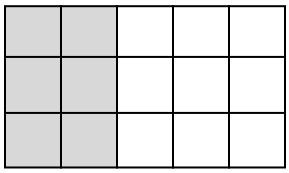

$\frac{6}{15}$

3. 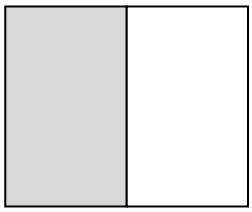

$\frac{1}{2}$

4. 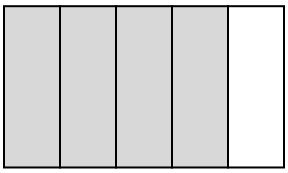

$\frac{4}{5}$

5. 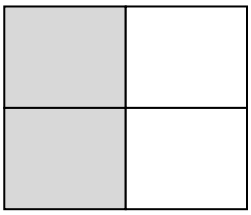

$\frac{2}{4}$ or $\frac{1}{2}$

6. 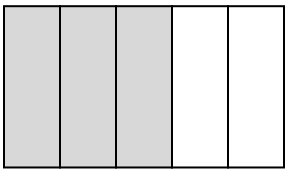

$\frac{3}{5}$

7. 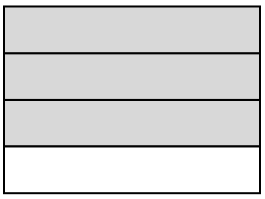

$\frac{3}{4}$

8. 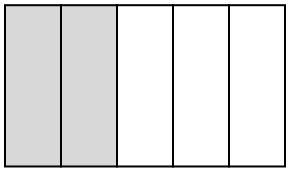

$\frac{2}{5}$

9. 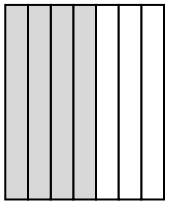

$\frac{4}{7}$

10. 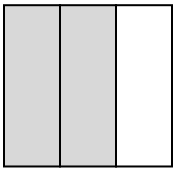

$\frac{2}{3}$

11. 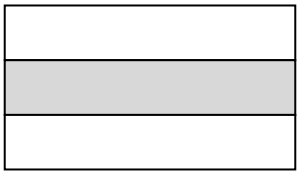

$\frac{1}{3}$

12. 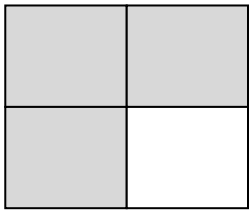

$\frac{3}{4}$

Copyright ©2010 T. Smith Publishing. All rights reserved.