Valentine's Count Worksheet 2
Counting to 10
Item 4866

Name _____

Valentine's Count

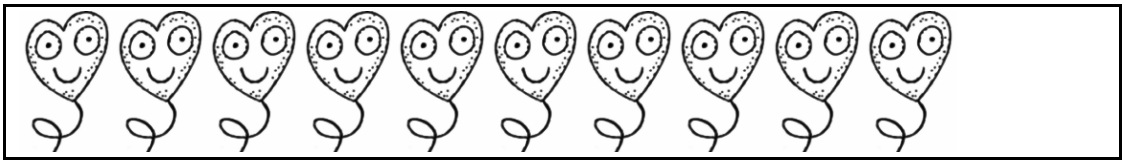

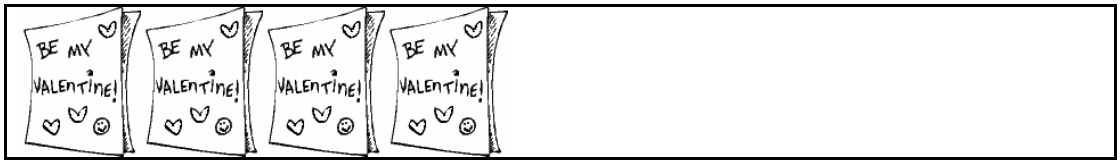

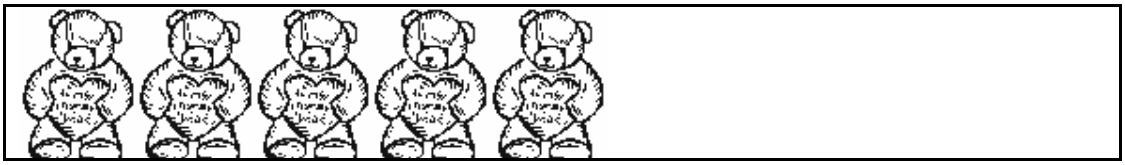

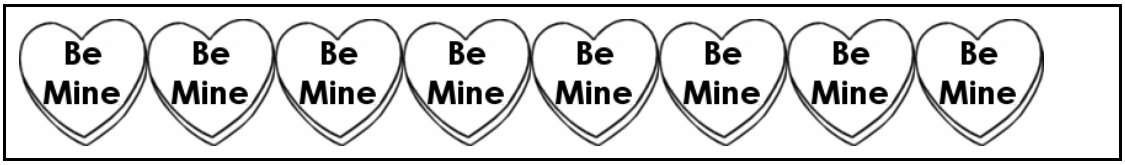

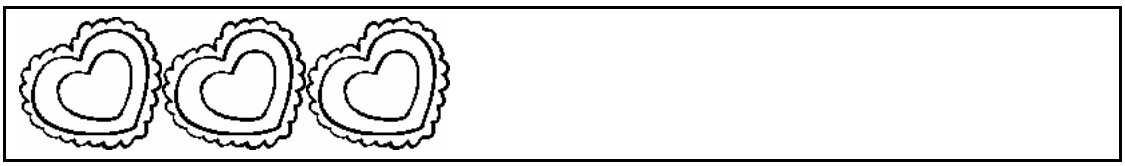

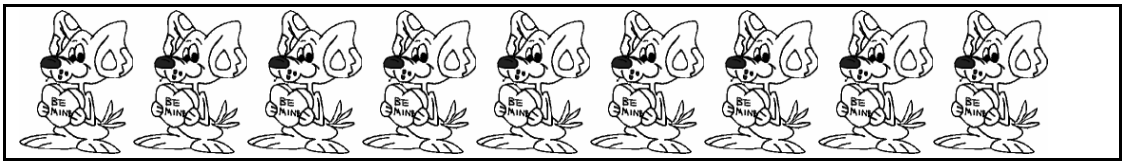

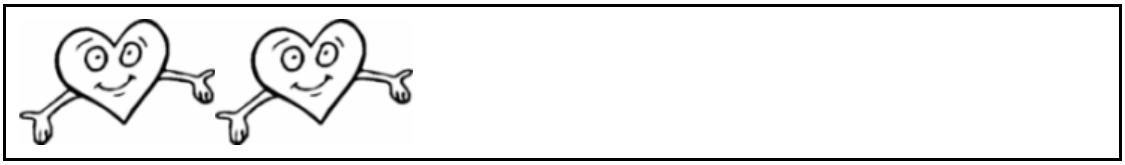

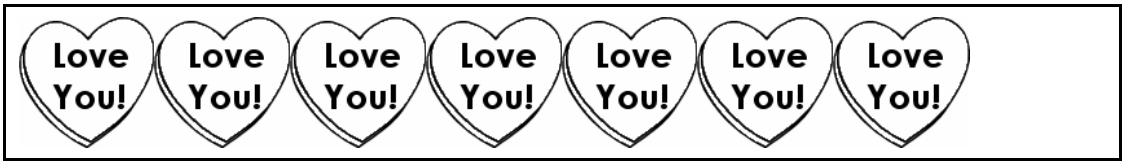

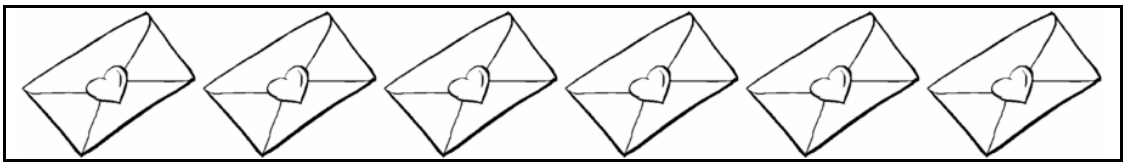

Count the items and write the number in the box.

Copyright ©2007 T. Smith Publishing. All rights reserved.

www.tlsbooks.com

Images © 2007 JupiterImages Corp.

Valentine's Count

Count the items and write the number in the box.

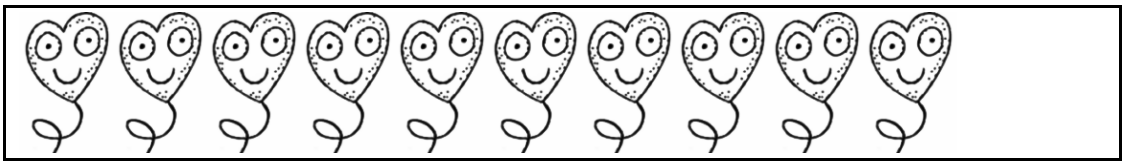

10

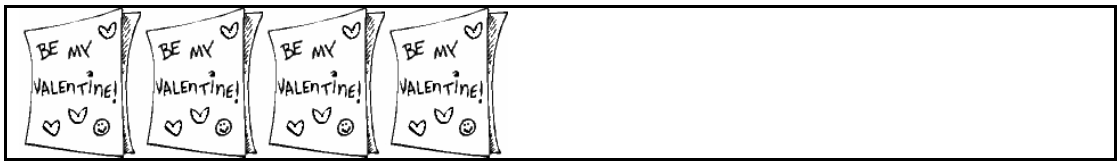

4

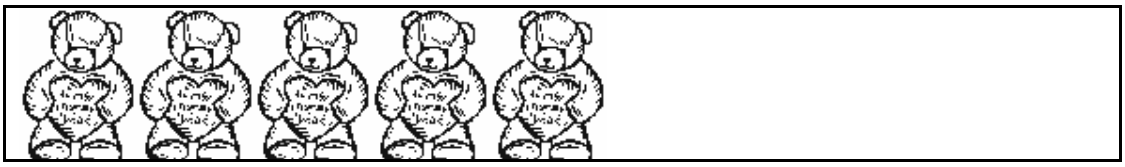

5

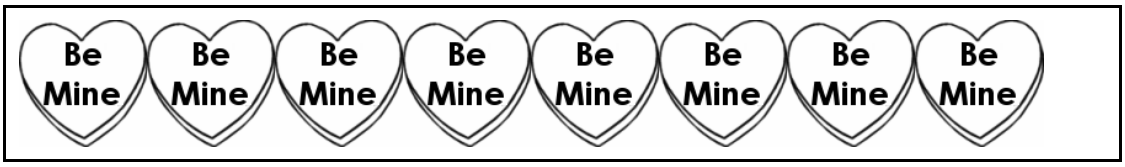

8

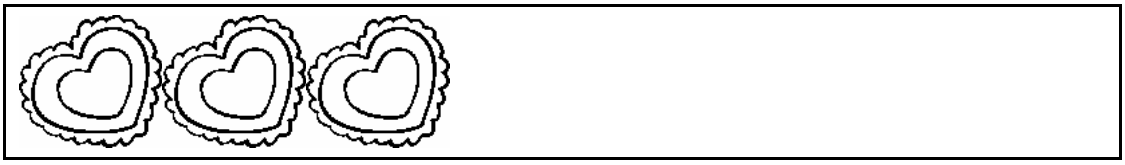

3

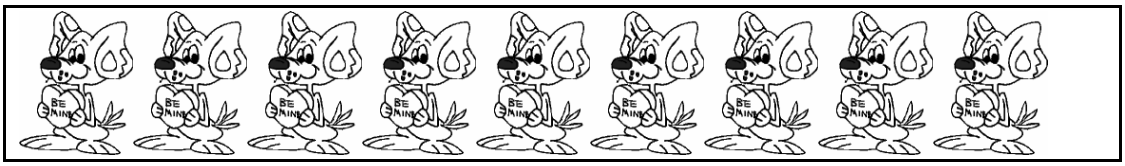

9

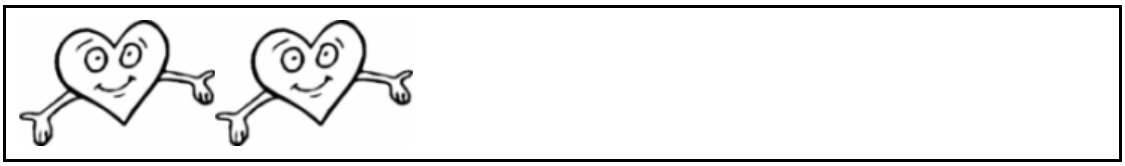

2

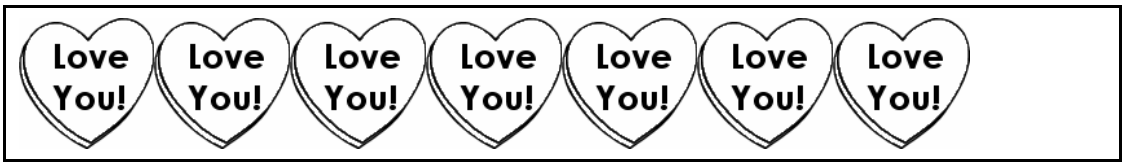

7

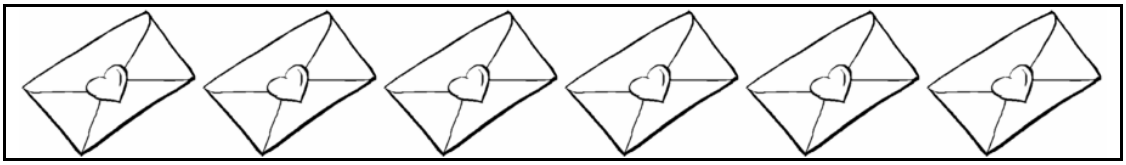

6

www.tlsbooks.com
Copyright ©2007 T. Smith Publishing. All rights reserved.
Images © 2007 JupiterImages Corp.