Name _____

Subtract

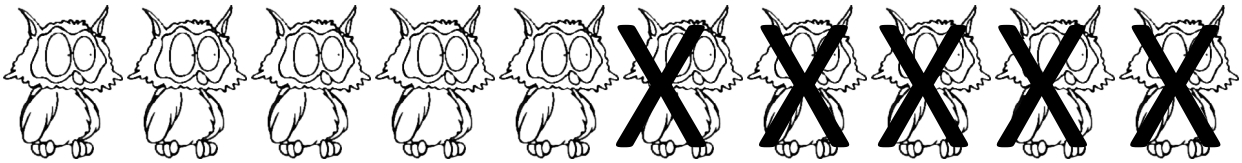

How many are left? 10 – 5 = _____

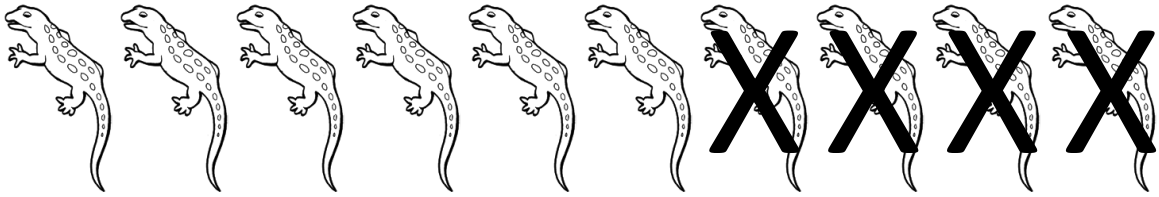

How many are left? 10 – 4 = _____

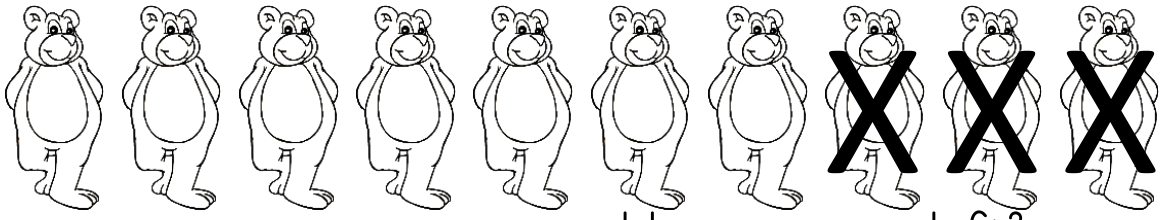

How many are left? 10 – 3 = _____

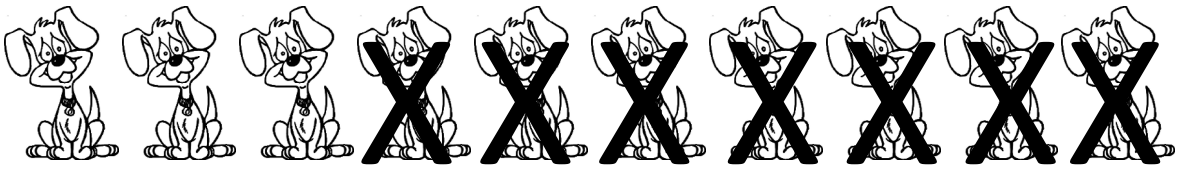

How many are left? 10 – 7 = _____

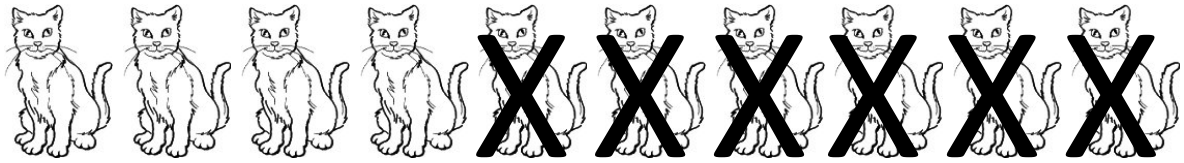

How many are left? 10 – 6 = _____

Copyright ©2009 T. Smith Publishing. All rights reserved.

Graphics ©2009 JupiterImages Corp.

Subtract

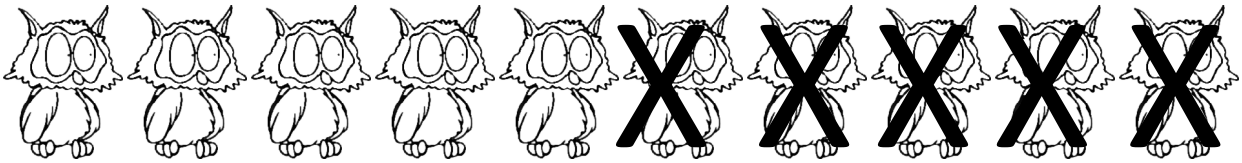

How many are left? 10 – 5 = 5

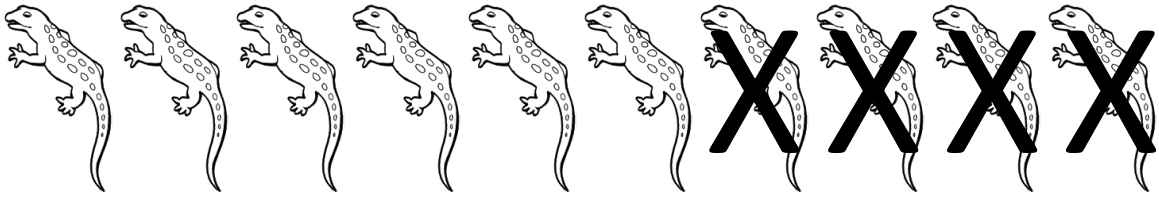

How many are left? 10 – 4 = 6

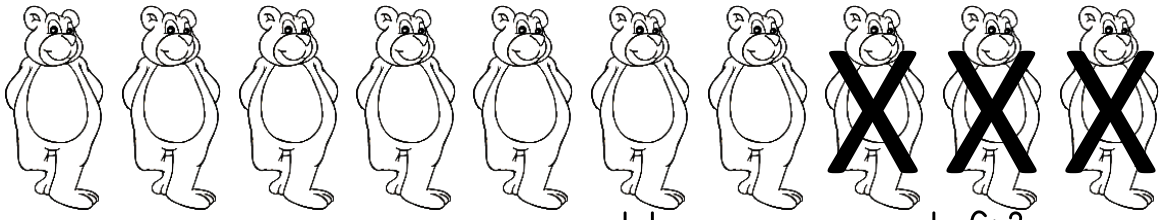

How many are left? 10 – 3 = 7

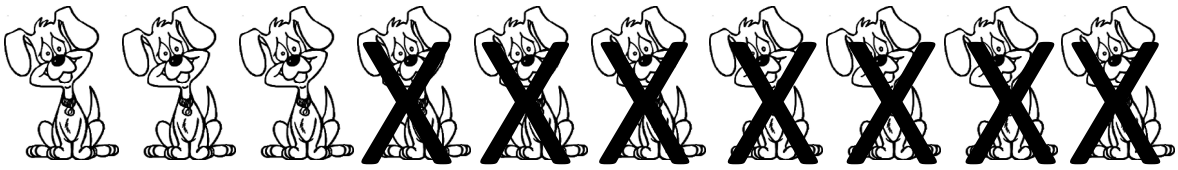

How many are left? 10 – 7 = 3

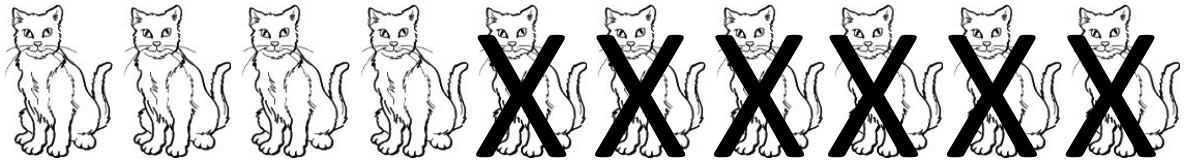

How many are left? 10 – 6 = 4

Copyright ©2009 T. Smith Publishing. All rights reserved.

Graphics ©2009 JupiterImages Corp.