Name _____

Three and Four

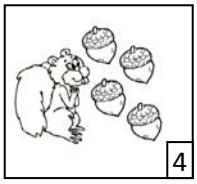

Draw the correct number of acorns for each squirrel.
Color the squirrels with 3 acorns.

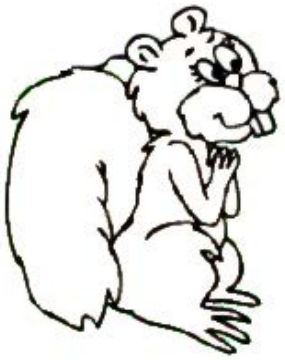

4

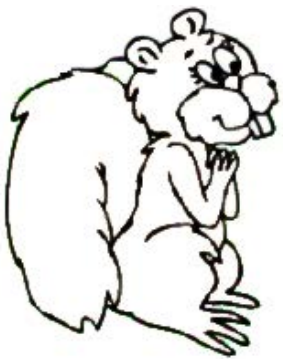

3

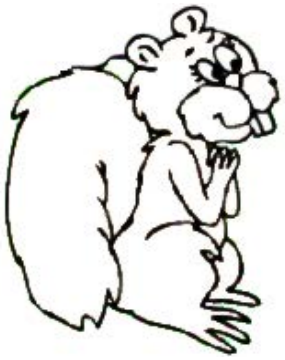

3

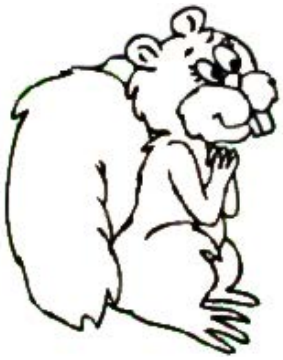

4

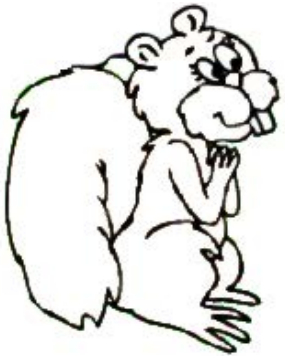

4

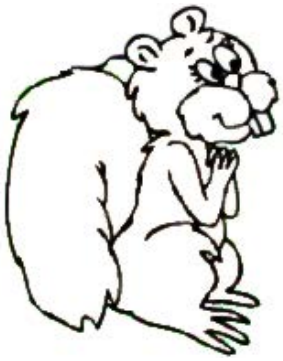

3

Copyright ©2009 T. Smith Publishing. All rights reserved.

Graphics ©2009 JupiterImages Corp

Name _____

Writing Numbers 3 and 4

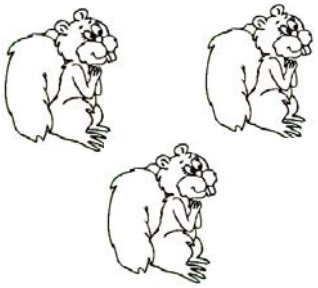

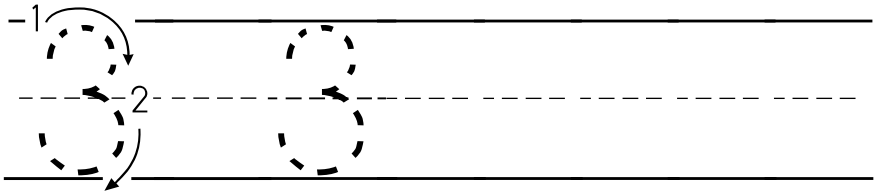

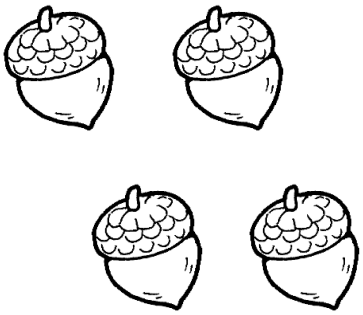

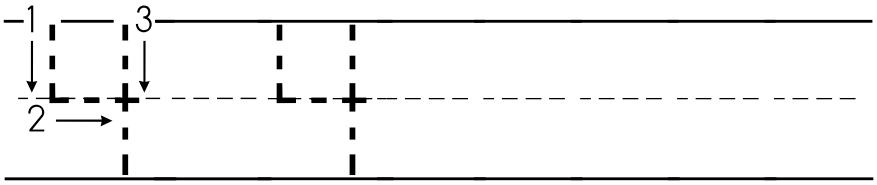

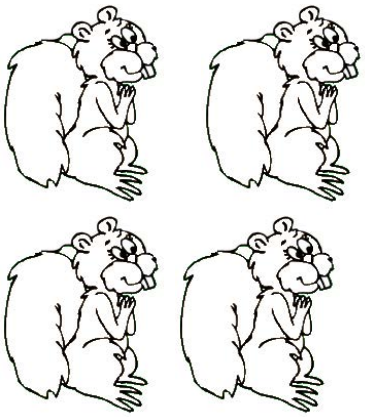

Trace each number twice, then write the number three times.

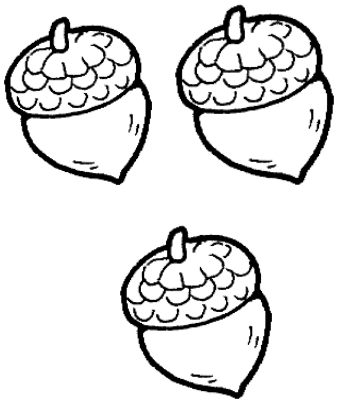

How many?

_____

_____

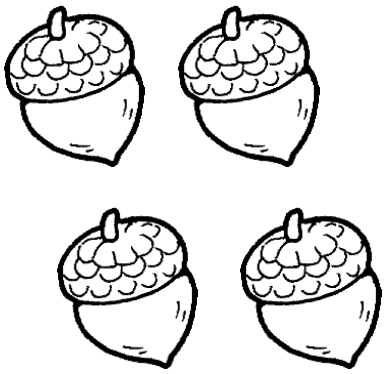

How many?

_____

_____

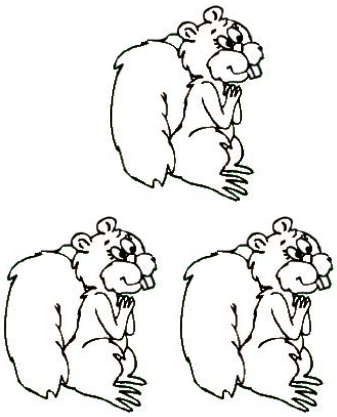

How many?

_____

_____

How many?

_____

_____

Copyright ©2009 T. Smith Publishing. All rights reserved.

Graphics ©2009 JupiterImages Corp