Count, Color, and Add Dogs Worksheet A
Item 3088A

Name _____

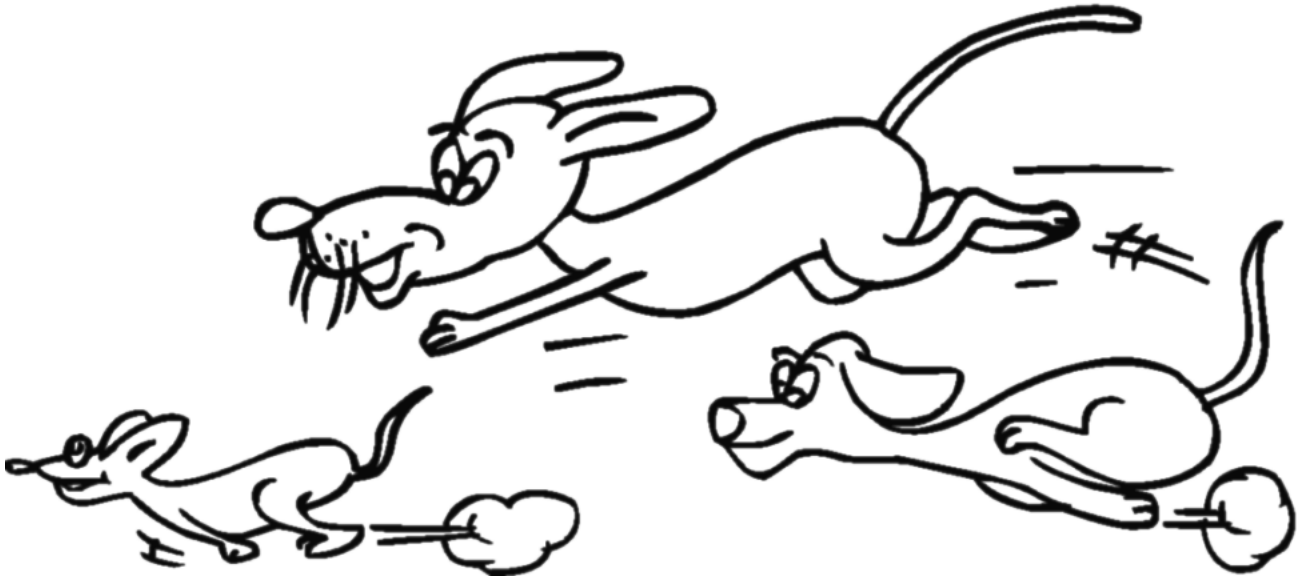

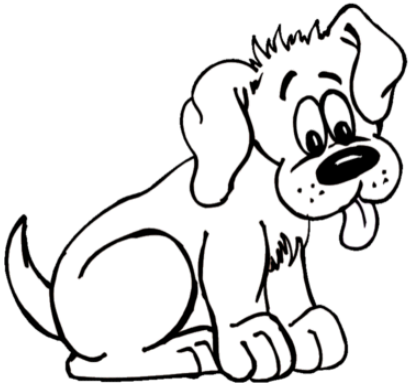

How many dogs are running? _____

How many dogs are sitting? _____

3 + 1 = ☐

Copyright ©2008 T. Smith Publishing. All rights reserved.

http://www.tlsbooks.com
Graphics ©2008 JupiterImages Corp.

Count, Color, and Add Dogs Worksheet B
Item 3088B

Name _____

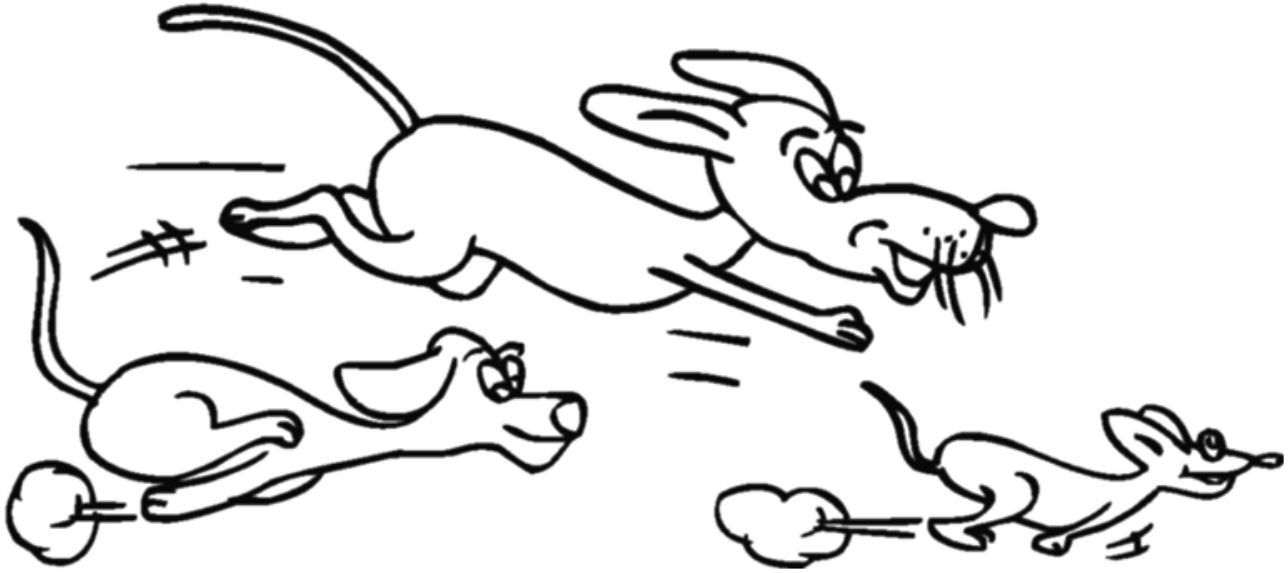

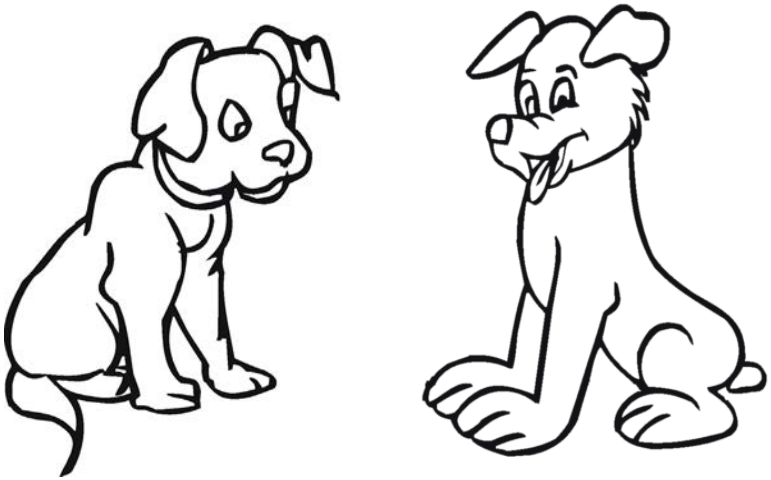

How many dogs are running? _____

How many dogs are sitting? _____

$$3 + 2 = \square$$

Copyright ©2008 T. Smith Publishing. All rights reserved.

http://www.tlsbooks.com

Graphics ©2008 JupiterImages Corp.

Count, Color, and Add Dogs Worksheet C
Item 3088C

Name _____

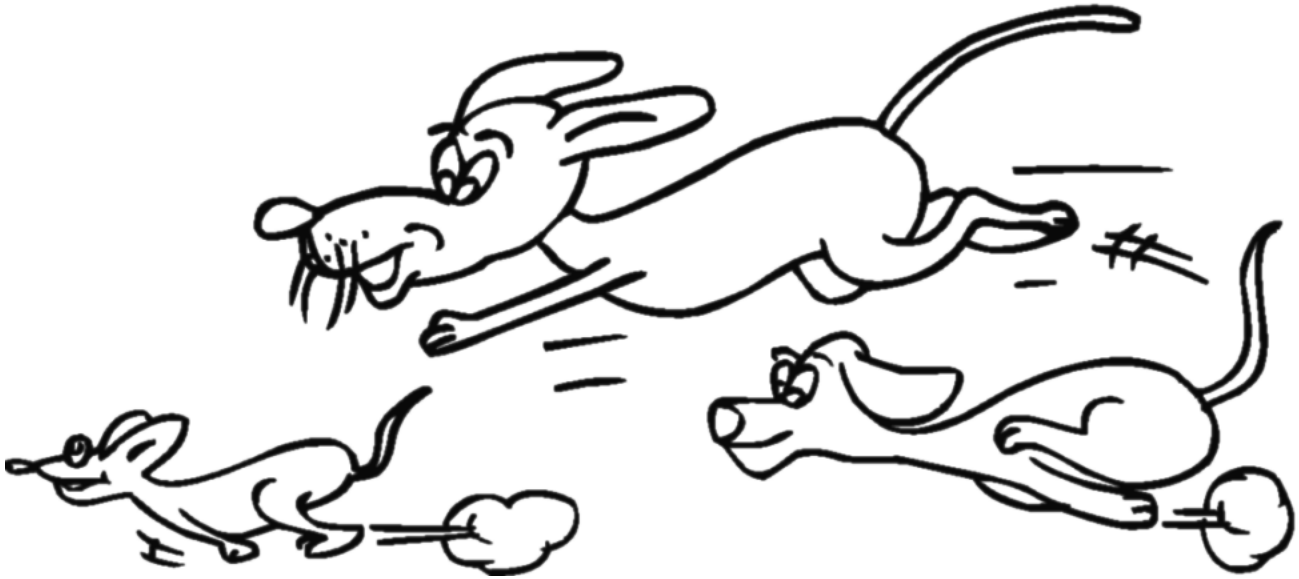

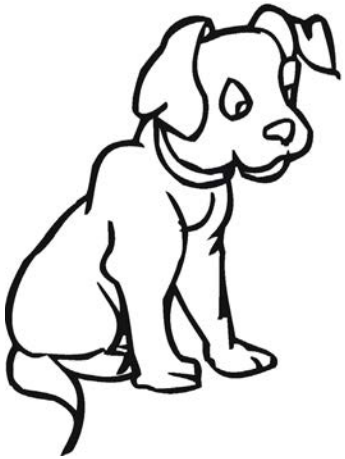

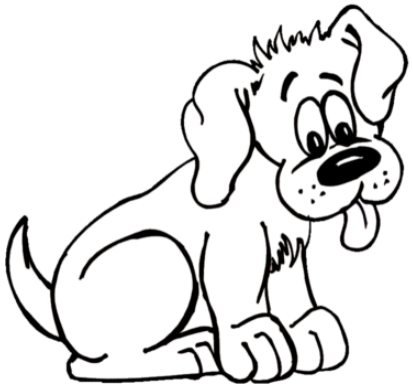

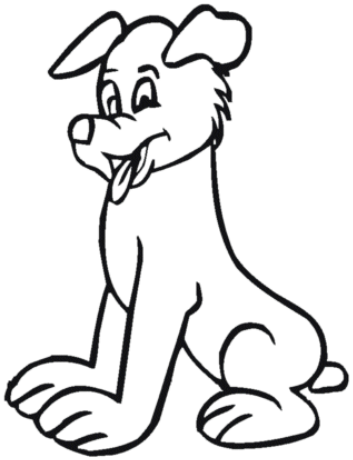

How many dogs are running? _____

How many dogs are sitting? _____

3 + 3 = ☐

Copyright ©2008 T. Smith Publishing. All rights reserved.

http://www.tlsbooks.com

Graphics ©2008 JupiterImages Corp.

Count, Color, and Add Dogs Worksheet D
Item 3088D

Name _____

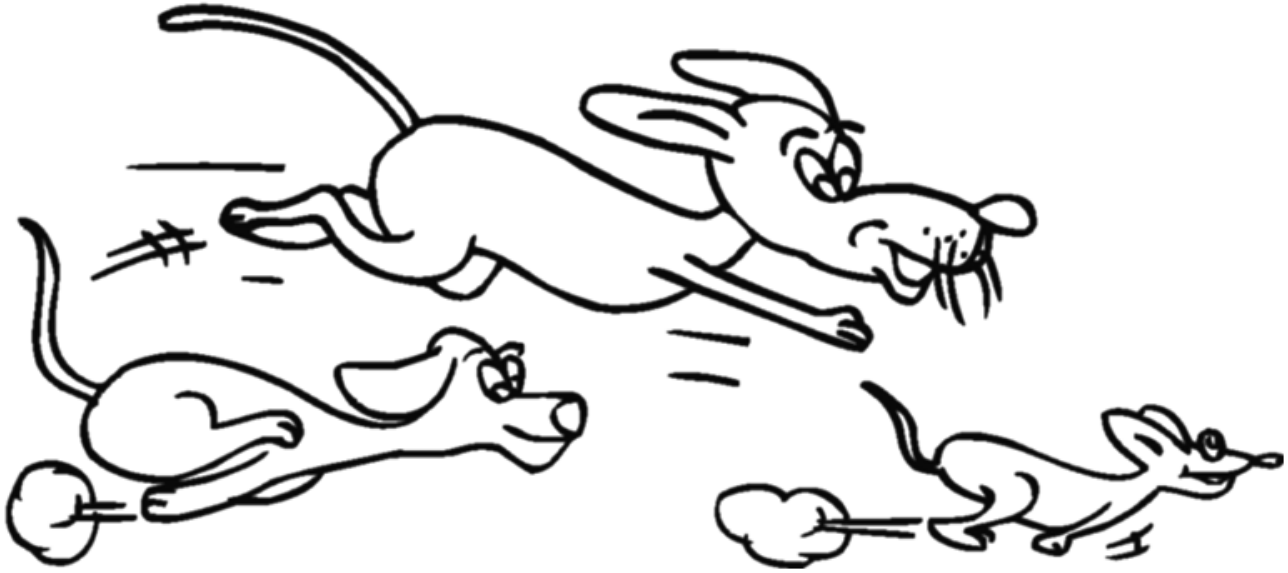

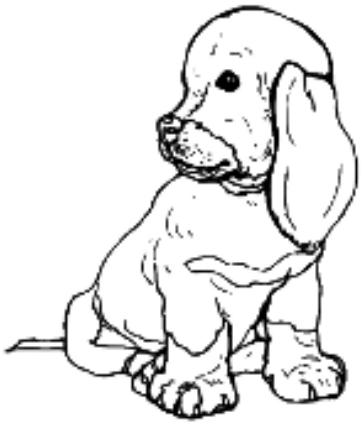

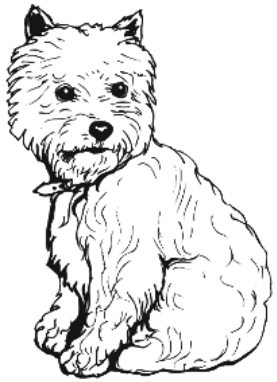

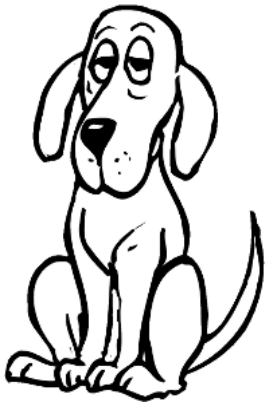

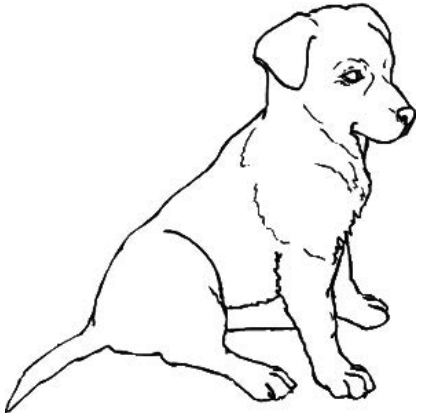

How many dogs are running? _____

How many dogs are sitting? _____

$$3 + 4 = \square$$

Copyright ©2008 T. Smith Publishing. All rights reserved.

http://www.tlsbooks.com

Graphics ©2008 JupiterImages Corp.

Count, Color, and Add Dogs Worksheet E
Item 3088E

Name _____

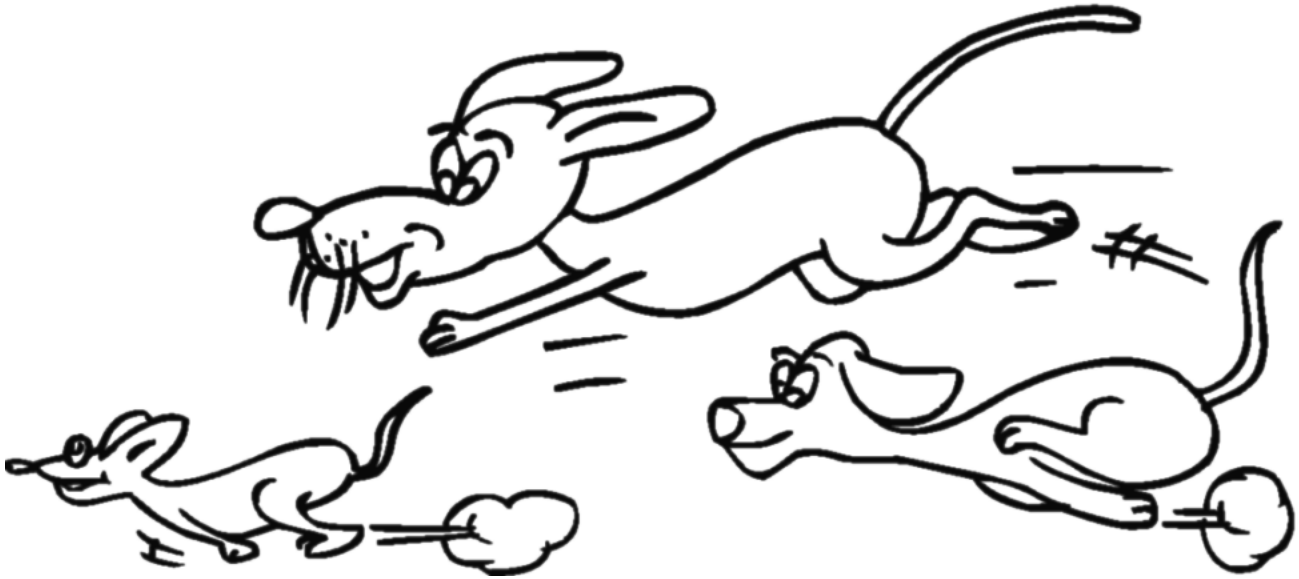

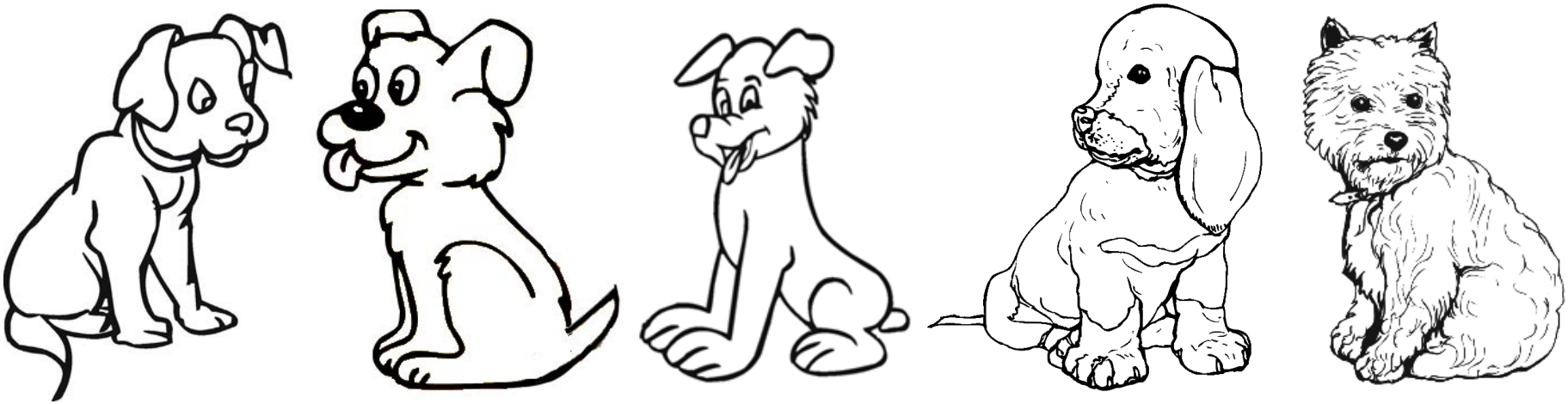

How many dogs are running? _____

How many dogs are sitting? _____

3 + 5 = ☐

Copyright ©2008 T. Smith Publishing. All rights reserved.

http://www.tlsbooks.com

Graphics ©2008 JupiterImages Corp.

Count, Color, and Add Dogs Worksheet
Item 3088

Name _____

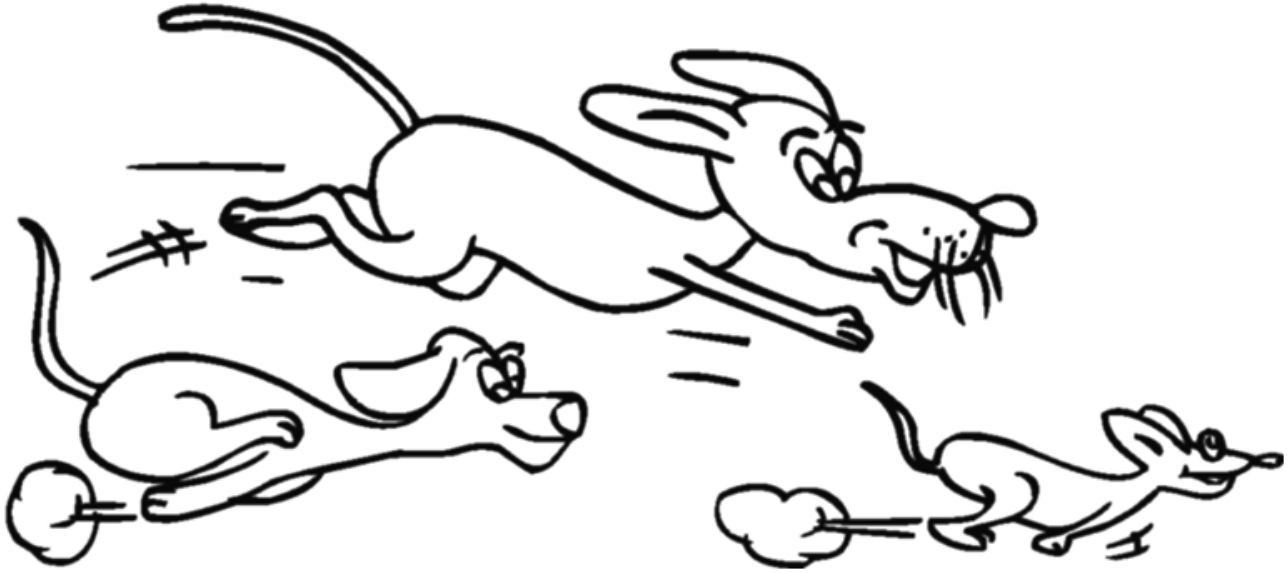

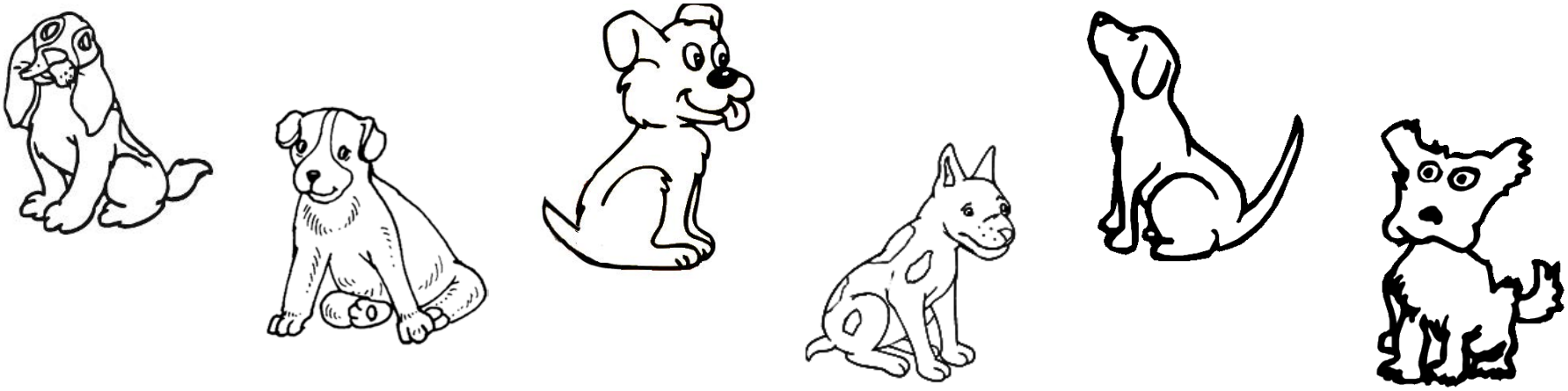

How many dogs are running? _____

How many dogs are sitting? _____

3 + 6 = ☐

Copyright ©2008 T. Smith Publishing. All rights reserved.

http://www.tlsbooks.com

Graphics ©2008 JupiterImages Corp.

Count, Color, and Add Dogs Worksheet
Item 3088

Name _____

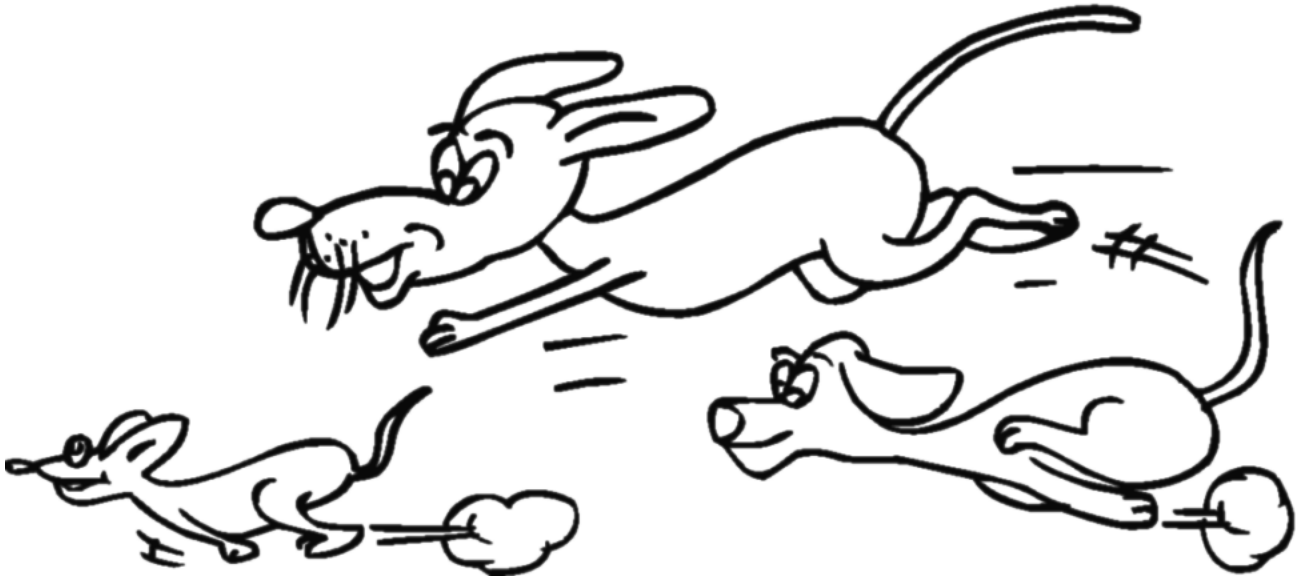

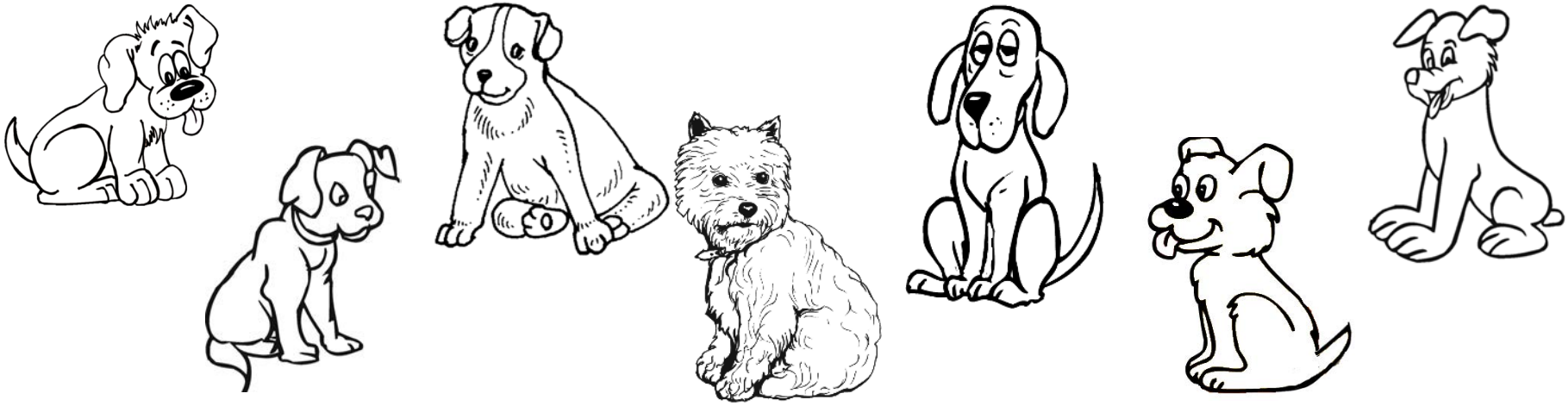

How many dogs are running? _____

How many dogs are sitting? _____

3 + 7 = ☐

Copyright ©2008 T. Smith Publishing. All rights reserved.

http://www.tlsbooks.com

Graphics ©2008 JupiterImages Corp.