How Many? Christmas Theme to 10
Item 4585

Name _____

How Many?

Circle the number that shows how many are in each group.

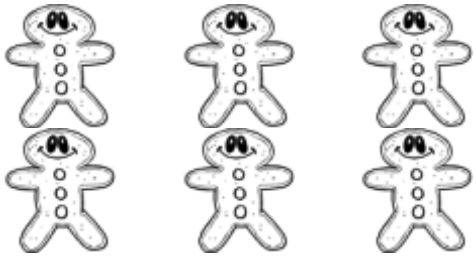

6 7 8 9 10

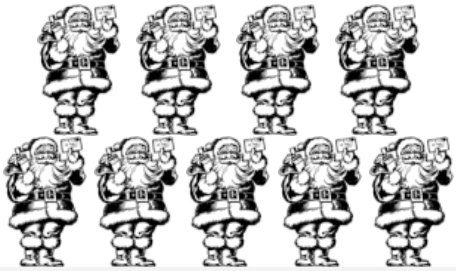

6 7 8 9 10

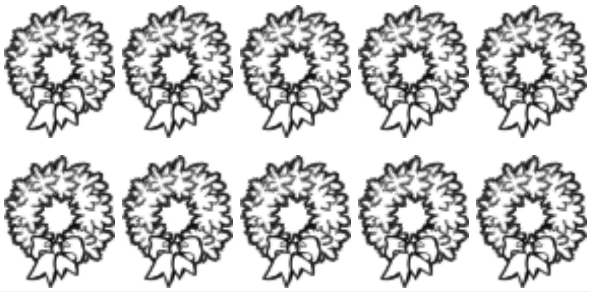

6 7 8 9 10

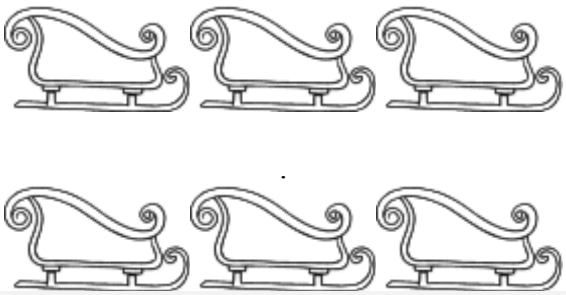

6 7 8 9 10

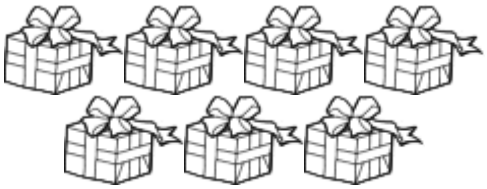

6 7 8 9 10

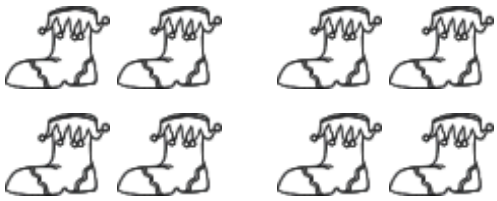

6 7 8 9 10

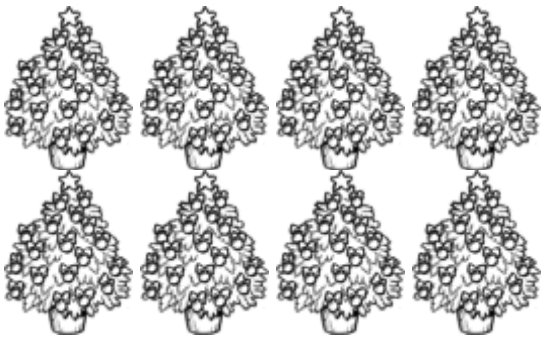

6 7 8 9 10

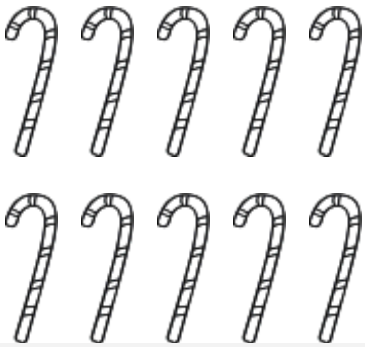

6 7 8 9 10

Copyright ©2007 T. Smith Publishing. All rights reserved.

www.tlsbooks.com

Graphics ©2007 JupiterImages Corp.

How Many? Christmas Theme to 10 Answer key
Item 4585

How Many?

Circle the number that shows how many are in each group.

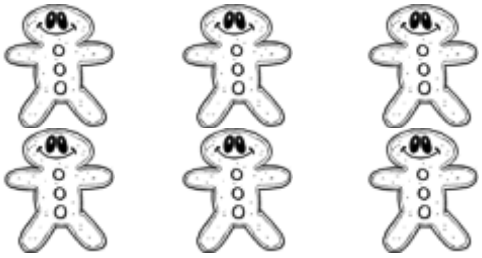

6 7 8 9 10

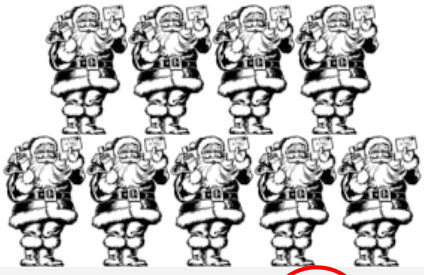

6 7 8 9 10

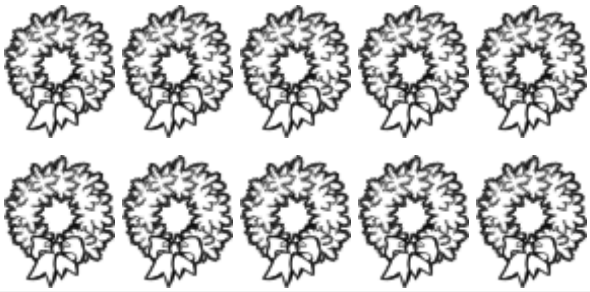

6 7 8 9 10

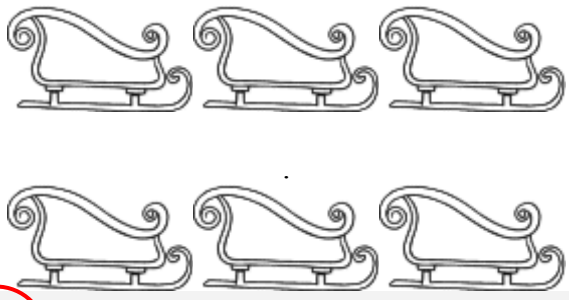

6 7 8 9 10

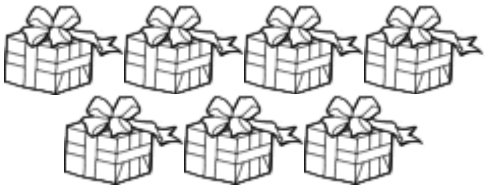

6 7 8 9 10

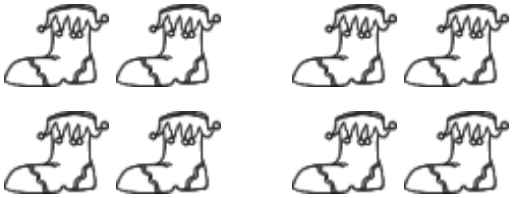

6 7 8 9 10

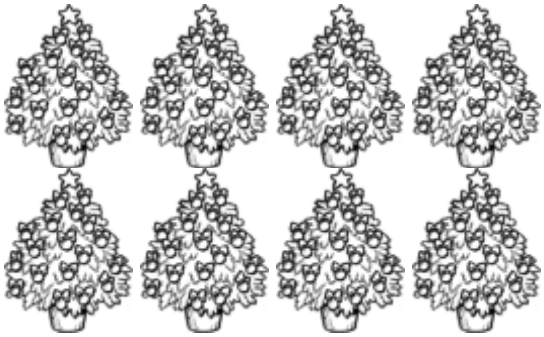

6 7 8 9 10

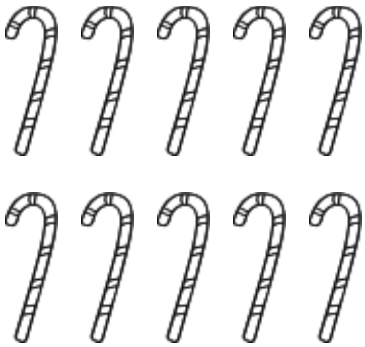

6 7 8 9 10

Copyright ©2007 T. Smith Publishing. All rights reserved.

www.tlsbooks.com
Graphics ©2007 JupiterImages Corp.