Name _____

How Many?

Count the objects in each box.

Write the number that tells how many.

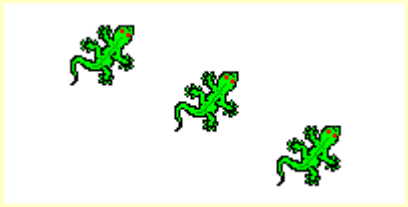

_____

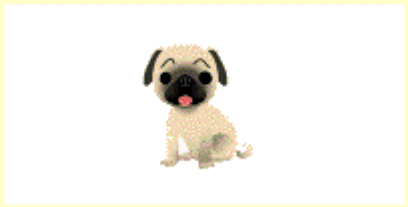

_____

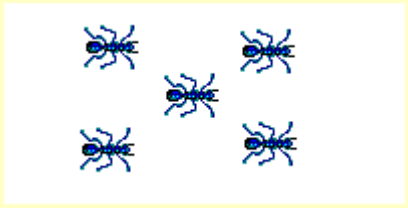

_____

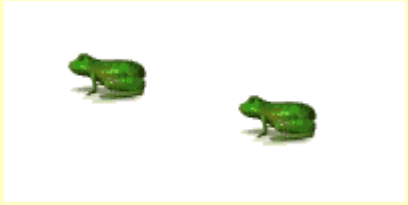

_____

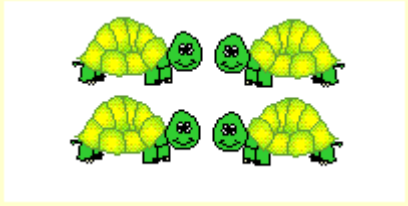

_____

Copyright ©2001 T. Smith Publishing. All rights reserved.

How Many Worksheet 1 Answer Key
Item 3955

How Many?

Count the objects in each box.

Write the number that tells how many.

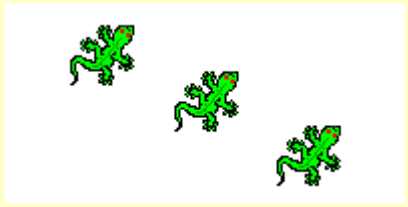

3

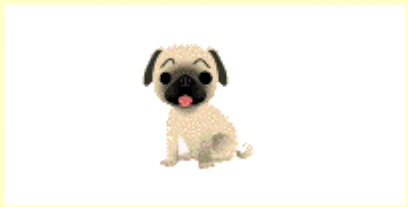

1

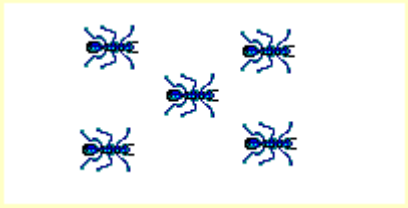

5

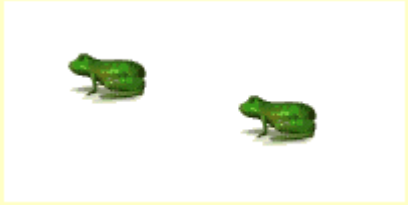

2

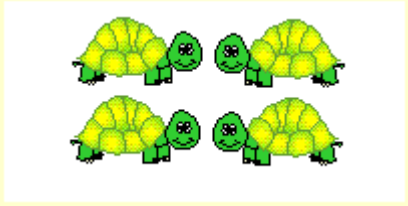

4

Copyright ©2001 T. Smith Publishing. All rights reserved.

Graphics courtesy of 321clipart