Name _____

Funny Fish Fractions

Circle the fraction that shows what part of each set is shaded.

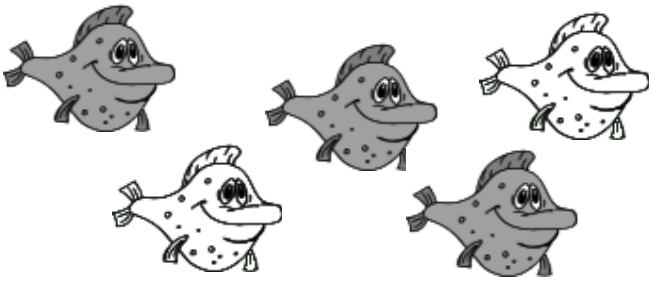

$\frac{2}{5}$ $\frac{1}{5}$ $\frac{3}{5}$

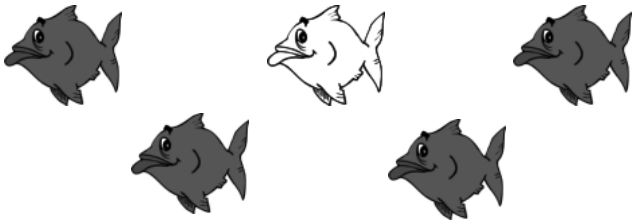

$\frac{3}{4}$ $\frac{1}{4}$ $\frac{4}{5}$

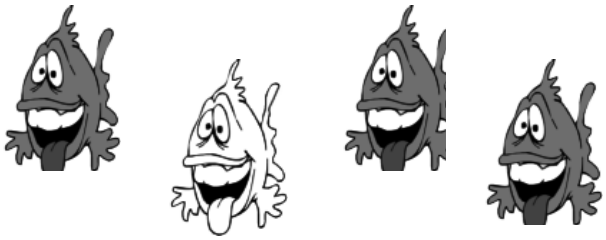

$\frac{1}{4}$ $\frac{3}{4}$ $\frac{4}{5}$

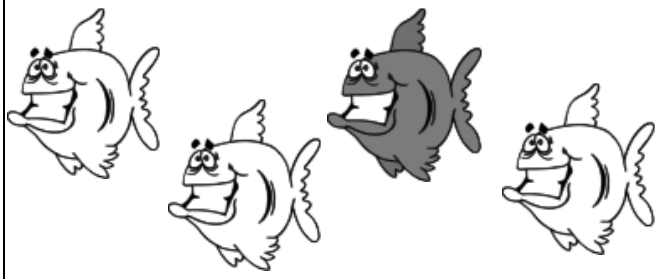

$\frac{1}{4}$ $\frac{4}{5}$ $\frac{3}{4}$

Write the fraction that shows what part of each set is shaded.

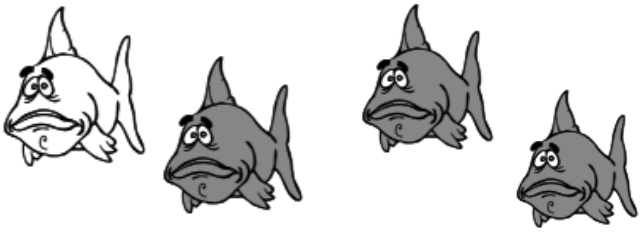

$\frac{\quad}{4}$

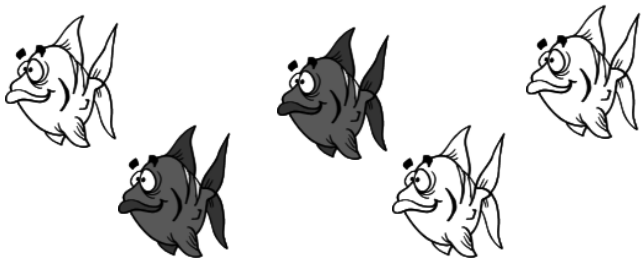

$\frac{\quad}{5}$

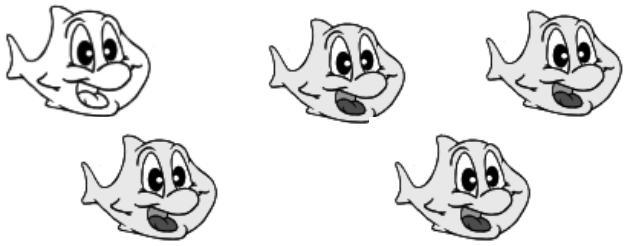

$\frac{\quad}{5}$

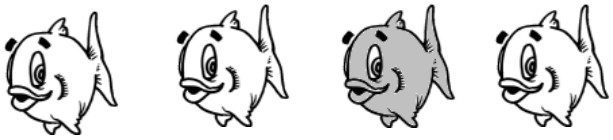

$\frac{\quad}{4}$

Copyright ©2008 T. Smith Publishing. All rights reserved.

Graphics ©2008 JupiterImages Corp.

Funny Fish Fractions

Circle the fraction that shows what part of each set is shaded.

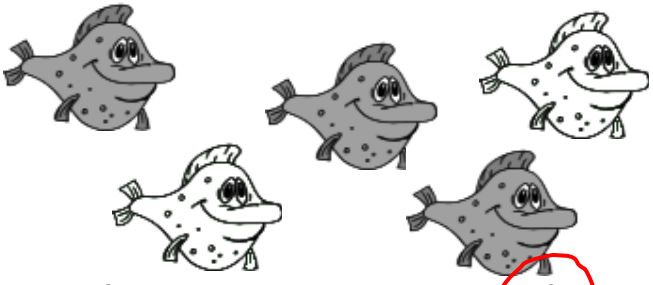

$\frac{2}{5}$ $\frac{1}{5}$ $\frac{3}{5}$

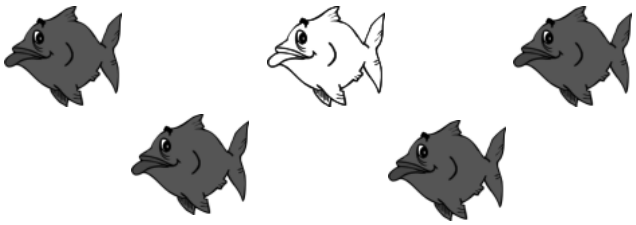

$\frac{3}{4}$ $\frac{1}{4}$ $\frac{4}{5}$

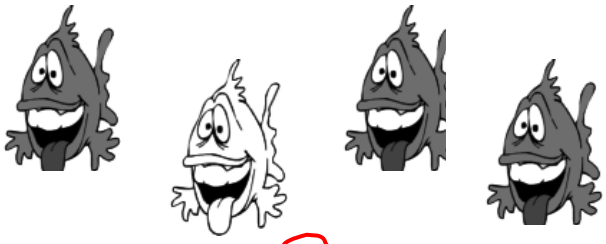

$\frac{1}{4}$ $\frac{3}{4}$ $\frac{4}{5}$

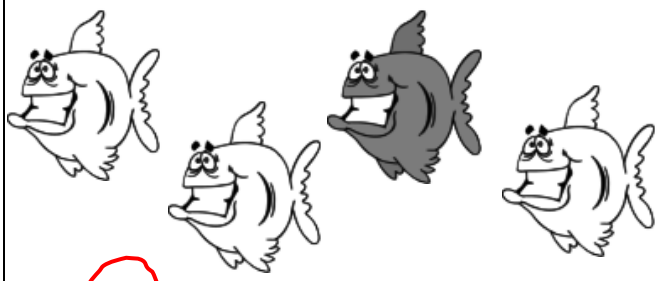

$\frac{1}{4}$ $\frac{4}{5}$ $\frac{3}{4}$

Write the fraction that shows what part of each set is shaded.

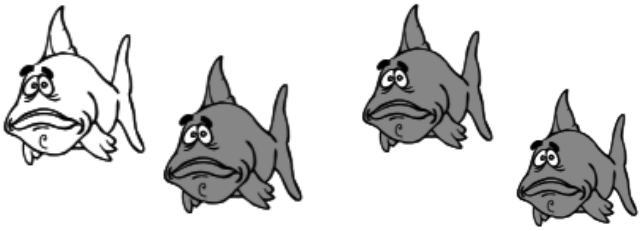

$\frac{3}{4}$

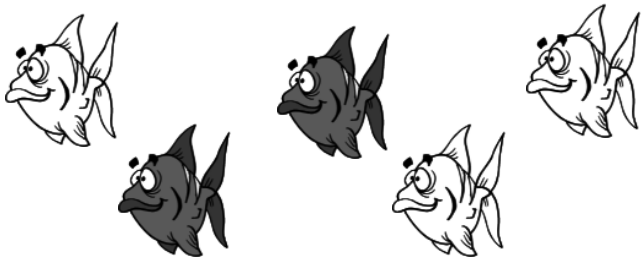

$\frac{2}{5}$

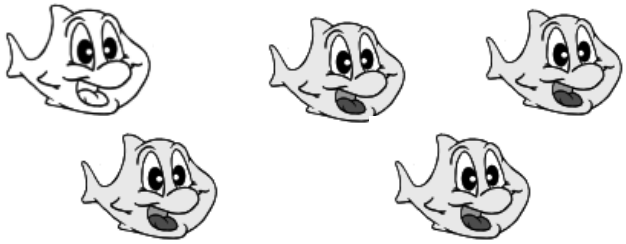

$\frac{4}{5}$

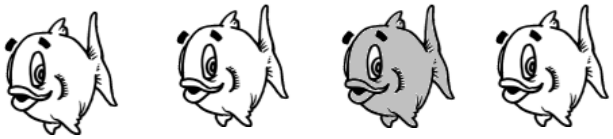

$\frac{1}{4}$

Copyright ©2008 T. Smith Publishing. All rights reserved.

Graphics ©2008 JupiterImages Corp.