How Many Ducks in the Pond worksheet 2a Name _____

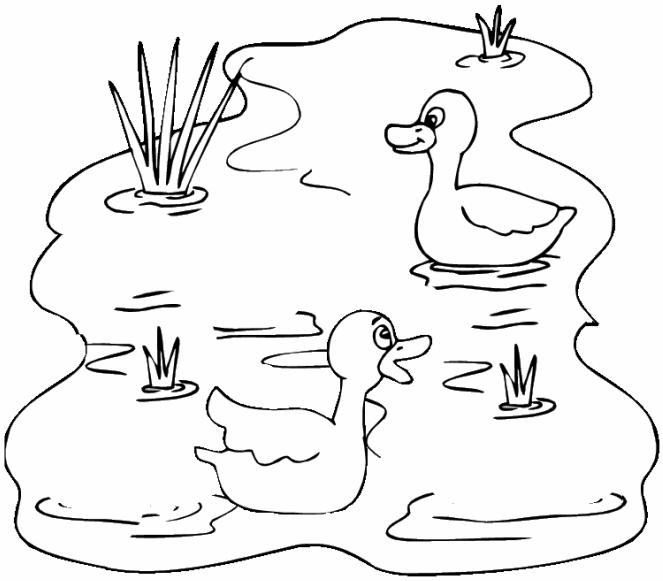

Write numbers in each square to complete the story.

There are ☐ ducks swimming in the pond.

☐ more ducks come to swim.

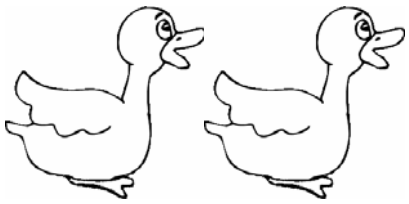

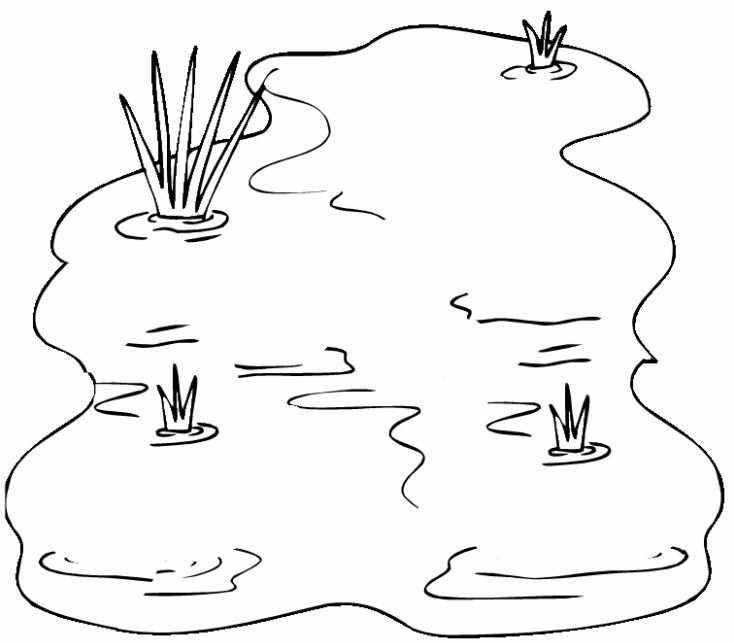

Now there are ☐ ducks swimming in the pond.

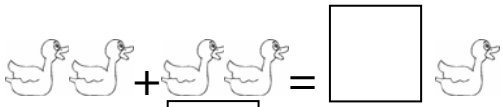

2 + 2 = ☐

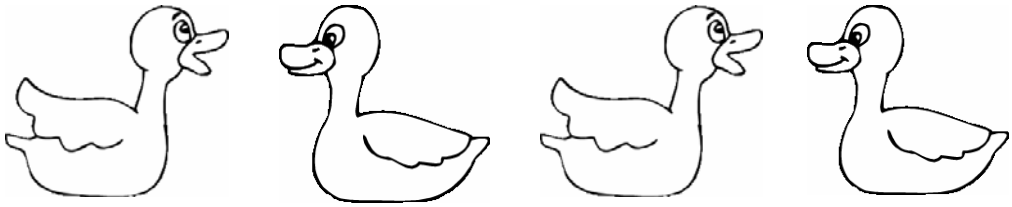

Cut out the ducks and glue them in the pond.

Copyright ©2007 T. Smith Publishing. All rights reserved. www.tlsbooks.com

Graphics © 2007 JupiterImages Corp

How Many Ducks in the Pond worksheet 2a answer key

Write numbers in each square to complete the story.

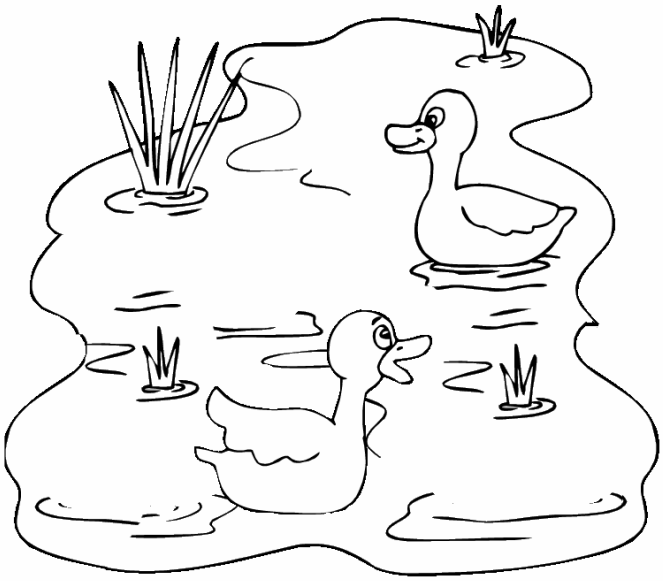

There are 2 ducks swimming in the pond.

2 more ducks come to swim.

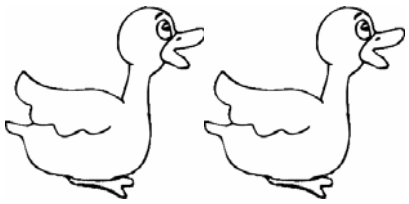

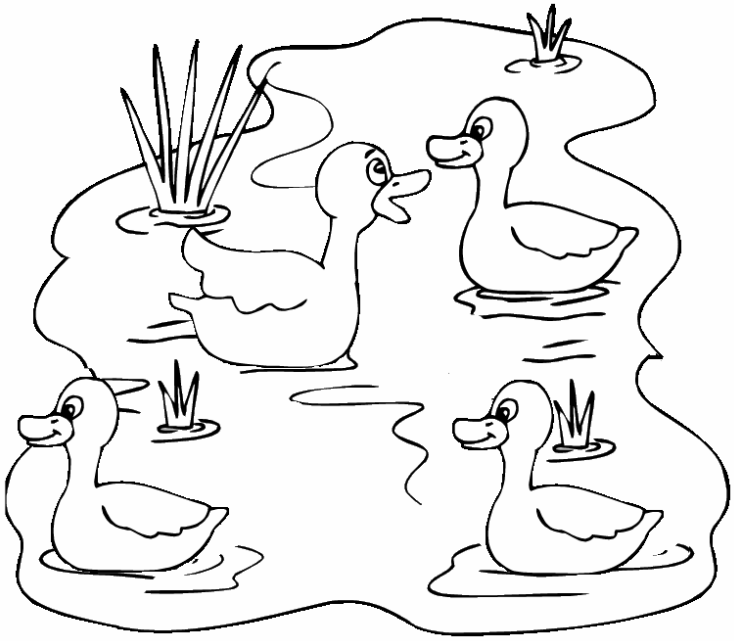

Now there are 4 ducks swimming in the pond.

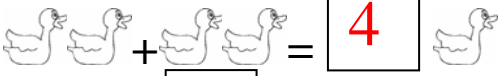

4 's

2 + 2 = 4

Copyright ©2007 T. Smith Publishing. All rights reserved.

Graphics © 2007 JupiterImages Corp

Write numbers in each square to complete the story.

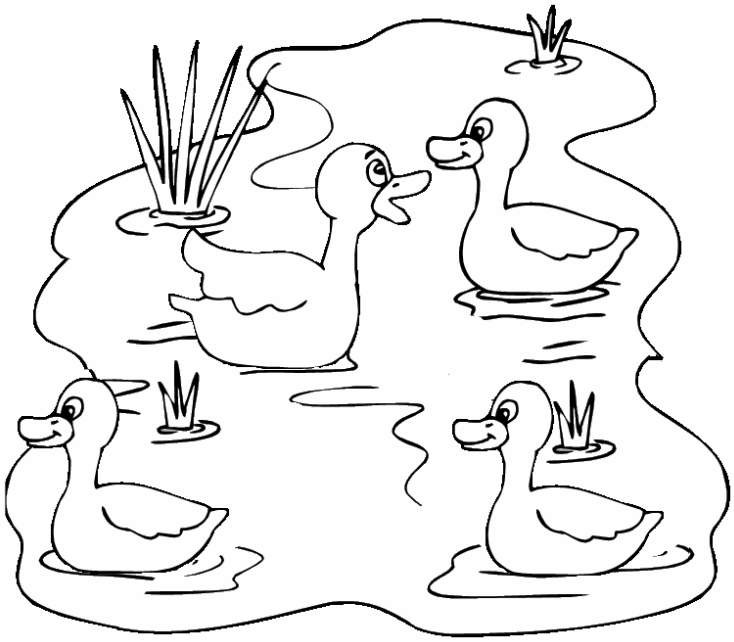

There are ☐ ducks swimming in the pond.

☐ ducks go for a walk.

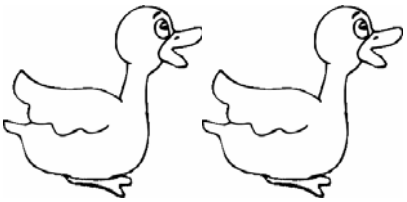

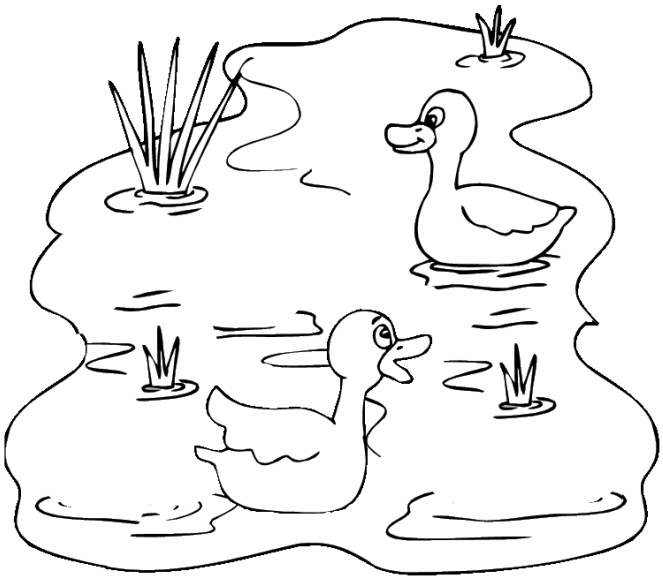

Now there are ☐ ducks swimming in the pond.

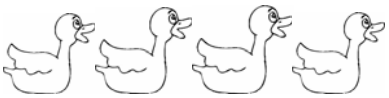

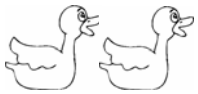

☐
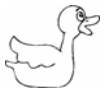
's

4 – 2 = ☐

Copyright ©2007 T. Smith Publishing. All rights reserved.

Graphics © 2007 JupiterImages Corp

How Many Ducks in the Pond worksheet 2 answer key

Write numbers in each square to complete the story.

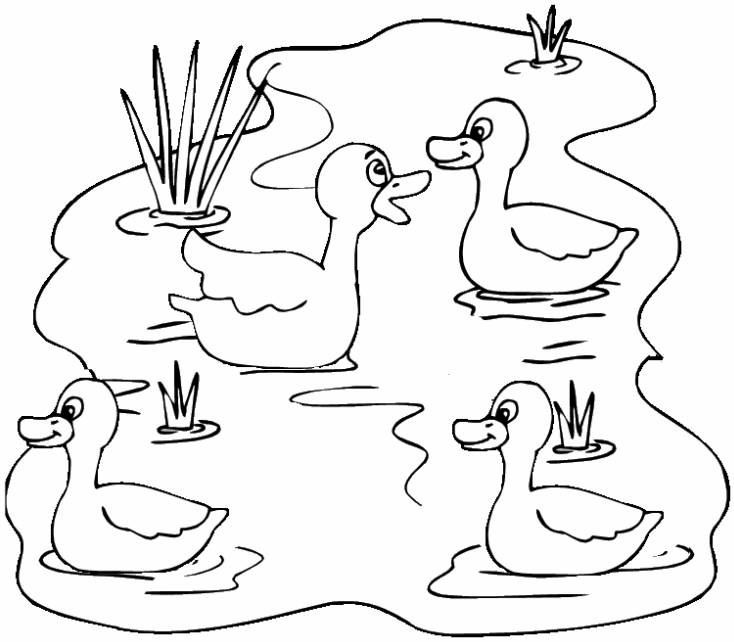

There are 4 ducks swimming in the pond.

2 ducks go for a walk.

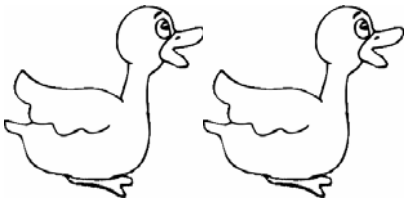

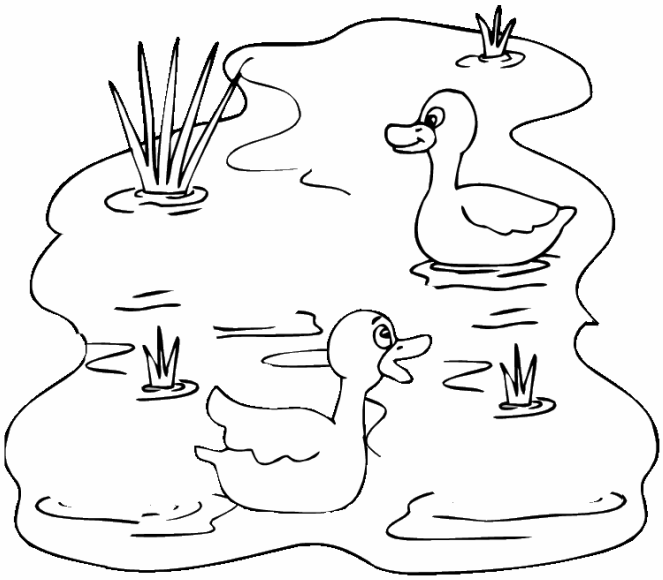

Now there are 2 ducks swimming in the pond.

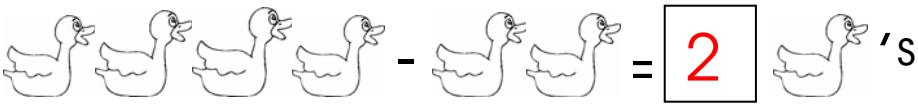

- = 2 's

4 – 2 = 2

Copyright ©2007 T. Smith Publishing. All rights reserved.

Graphics © 2007 JupiterImages Corp