Dog Bones 9 and 10
Item 3966-1

Name _____

Nine and Ten

Draw the correct number of bones for each dog.
Color the pictures with 9 bones.

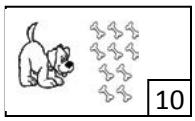

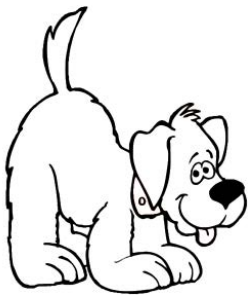

10

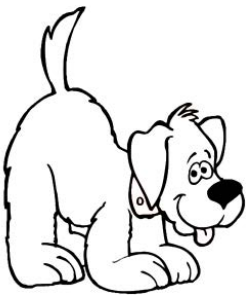

9

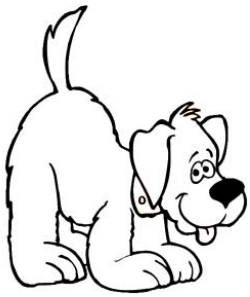

9

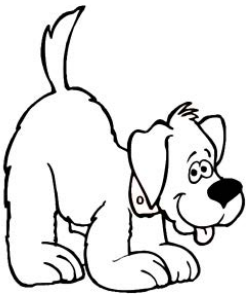

10

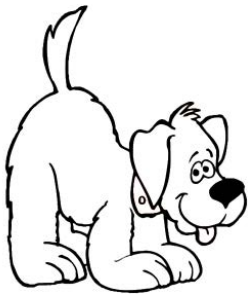

10

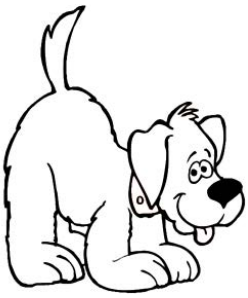

9

www.tlsbooks.com

Copyright ©2009 T. Smith Publishing. All rights reserved.

Graphics ©2009 JupiterImages Corp.

Name _____

Writing Numbers 9 and 10

Trace each number, then write the number two times.

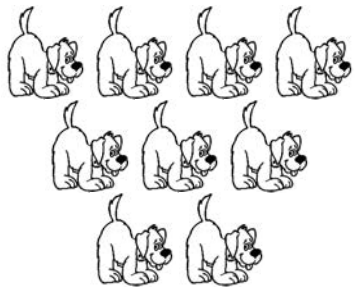

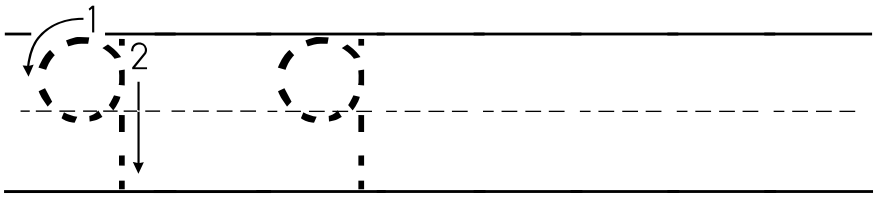

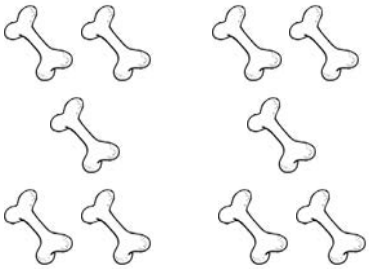

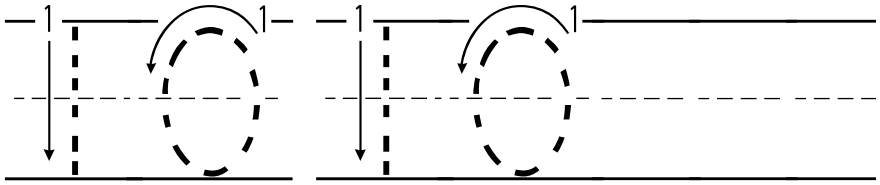

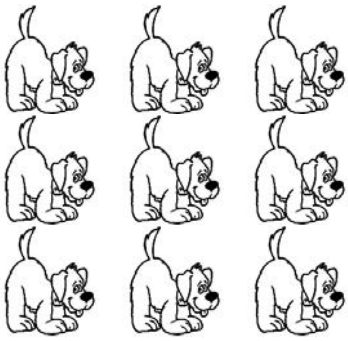

How many?

_____

_____

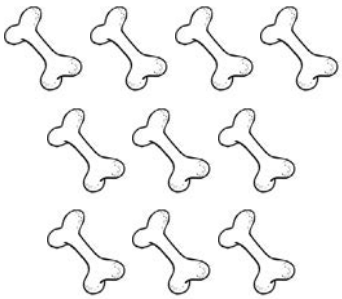

How many?

_____

_____

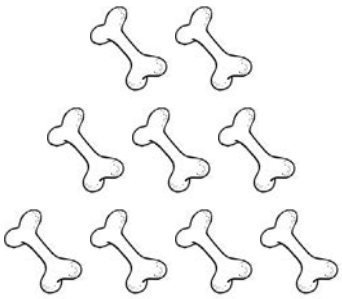

How many?

_____

_____

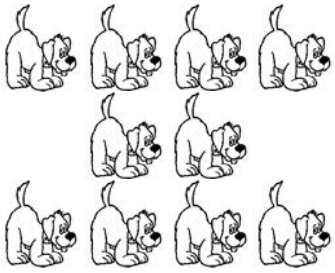

How many?

_____

_____

Copyright ©2009 T. Smith Publishing. All rights reserved.

Graphics ©2009 JupiterImages Corp