

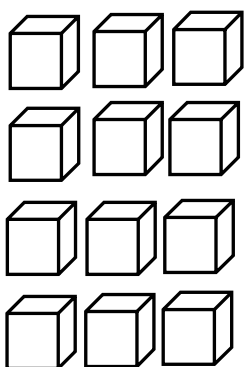



Counting to Thirty


Count the shapes and write the number on the line.




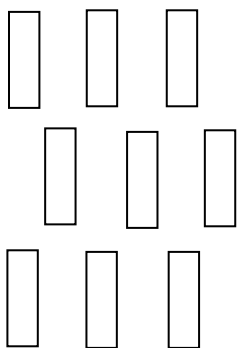

















Counting to Thirty

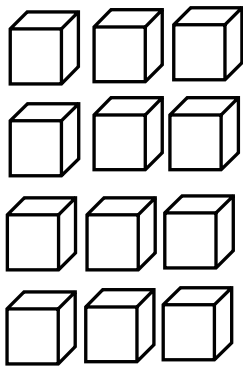
Count the shapes and write the number on the line.




25




12




12



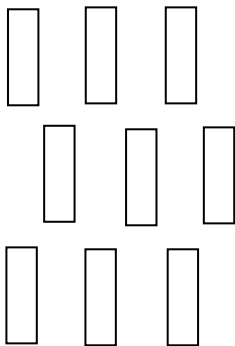
15




20



18



9



16