Name _____

Counting Practice 7 – 10

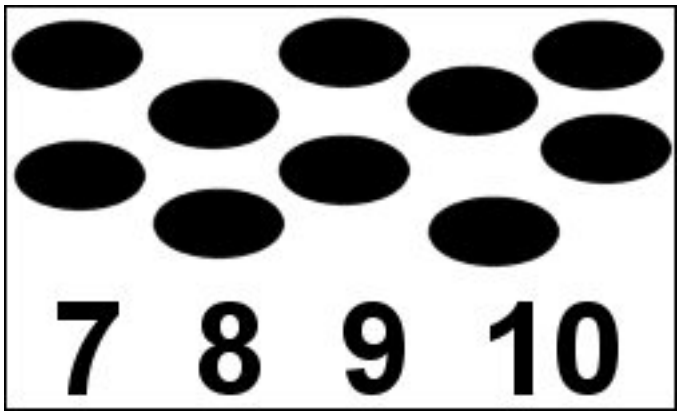

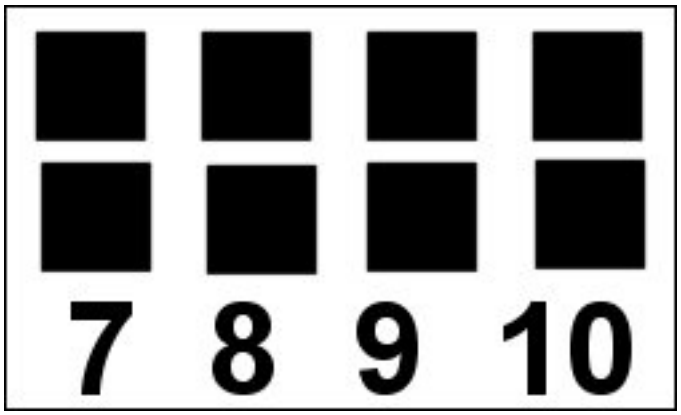

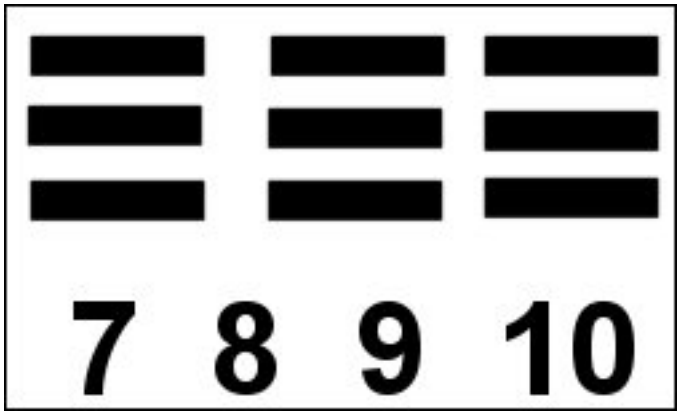

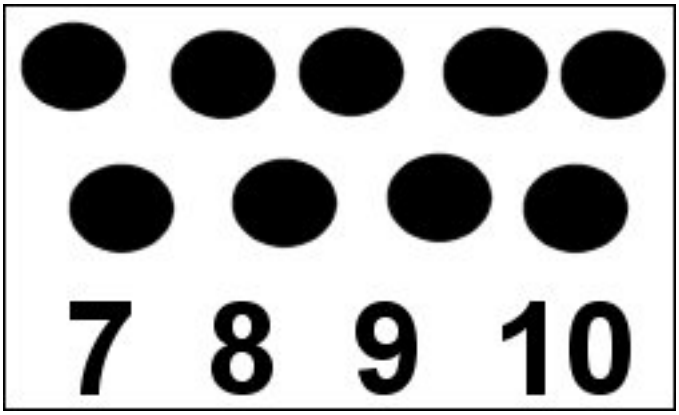

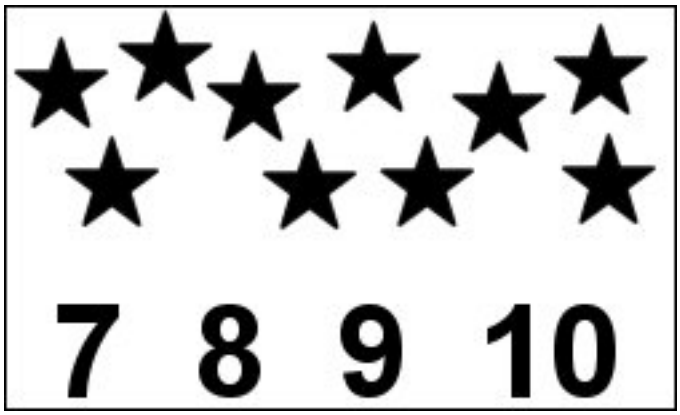

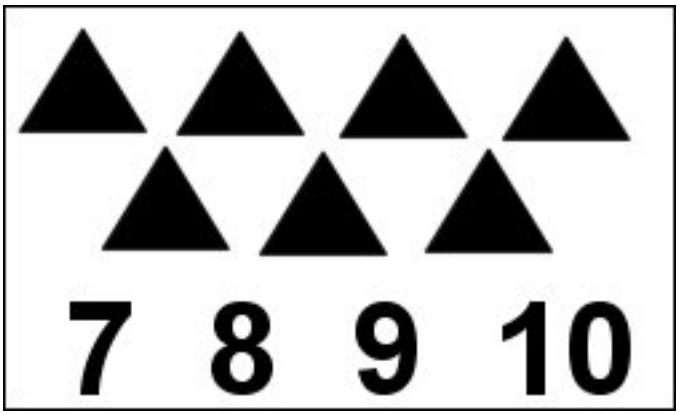

Draw a circle around the numeral which tells how many in each group.

Copyright ©2005 T. Smith Publishing. All rights reserved.

Counting Practice 7 – 10

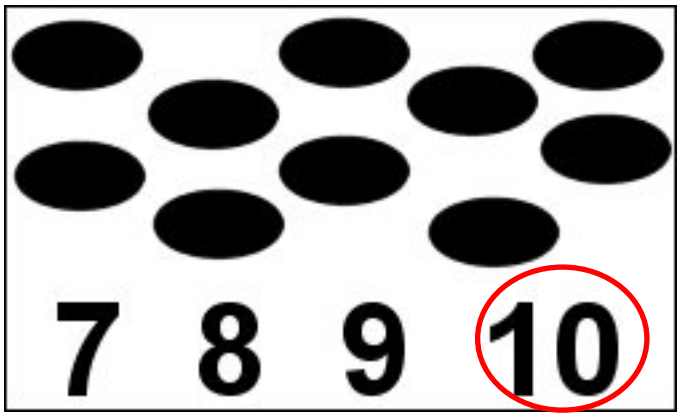

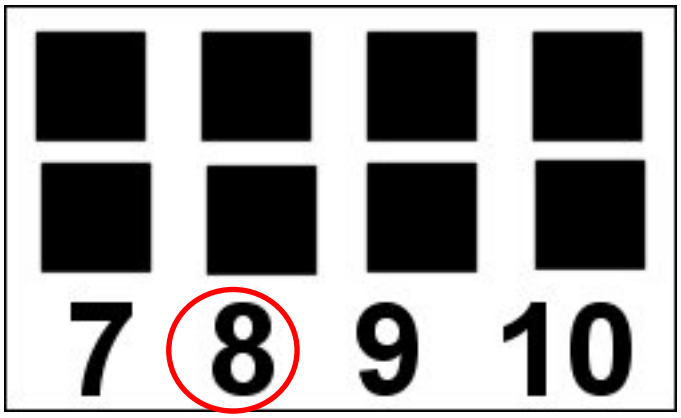

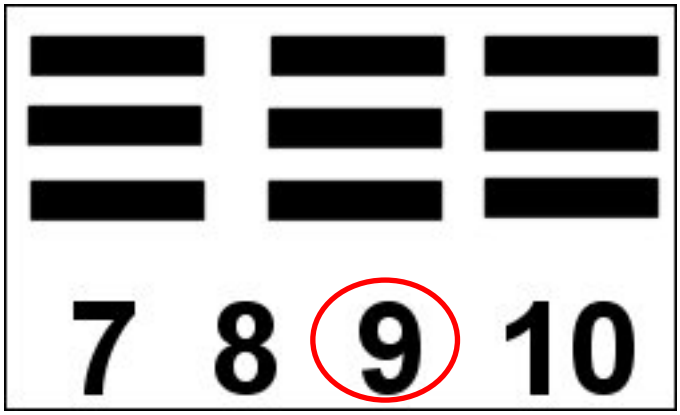

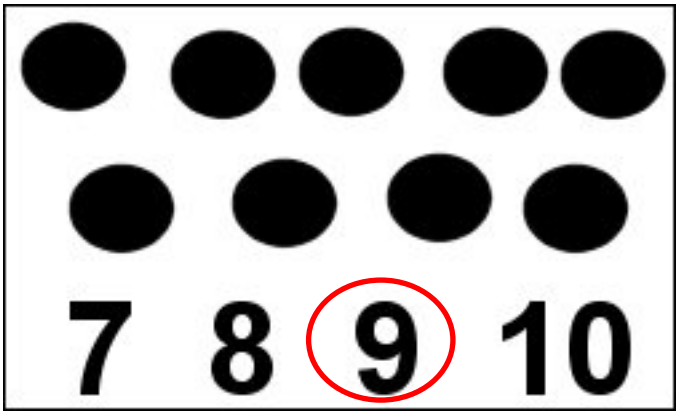

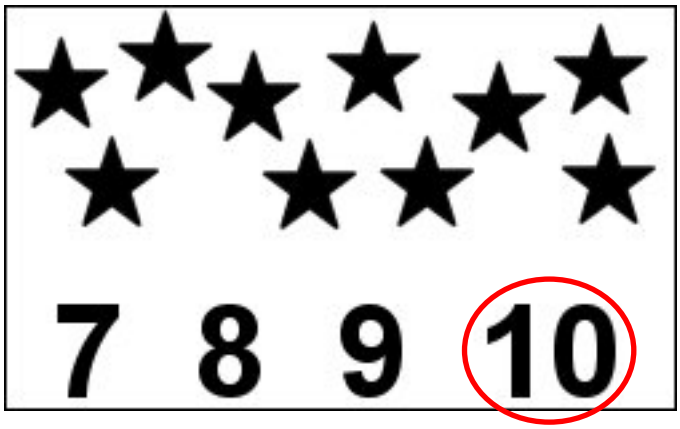

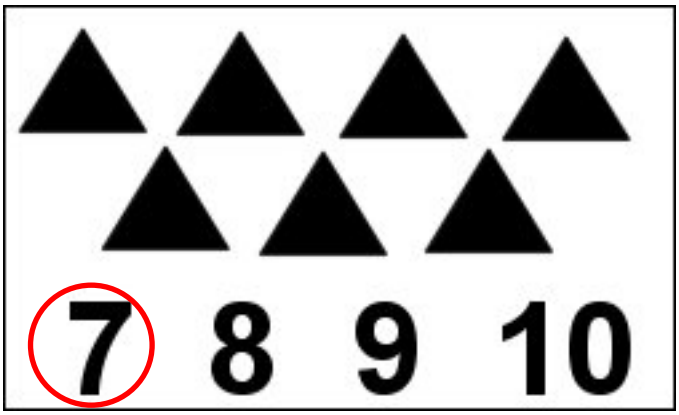

Draw a circle around the numeral which tells how many in each group.

Copyright ©2005 T. Smith Publishing. All rights reserved.