Name _____

Five and Six

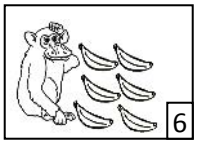

Draw the correct number of bananas for each chimpanzee.
Color the pictures with 6 bananas.

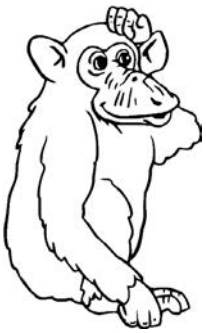

5

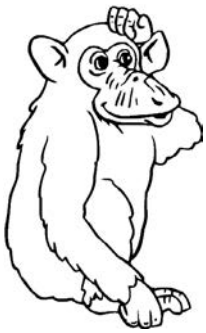

6

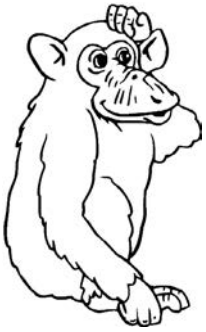

6

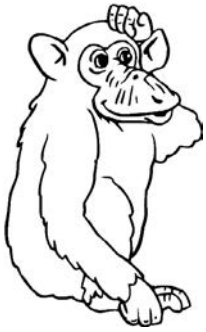

5

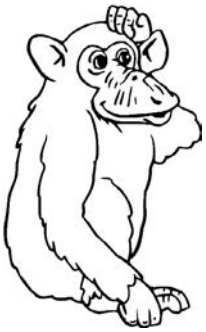

5

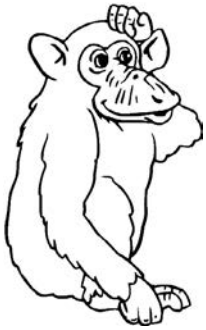

6

Copyright ©2009 T. Smith Publishing. All rights reserved.

Graphics ©2009 JupiterImages Corp.

Name _____

Writing Numbers 5 and 6

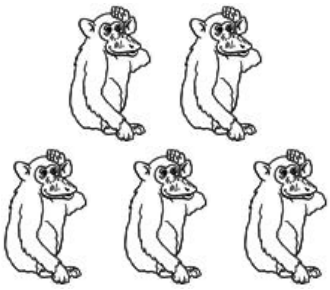

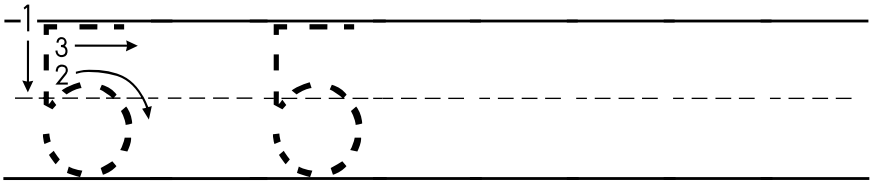

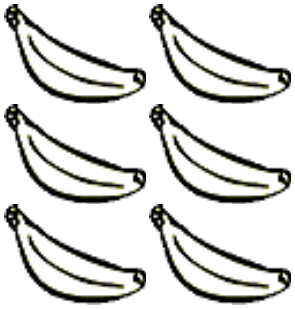

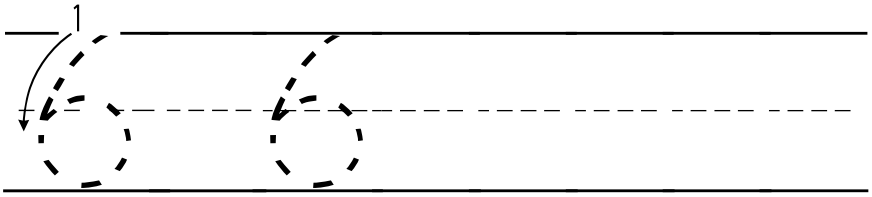

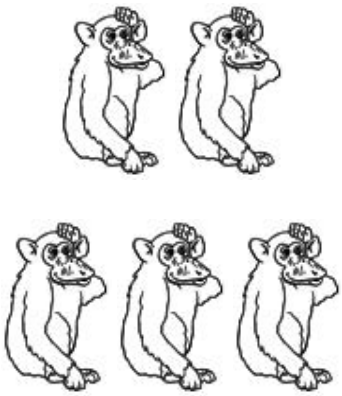

Trace each number twice, then write the number three times.

How many?

_____

_____

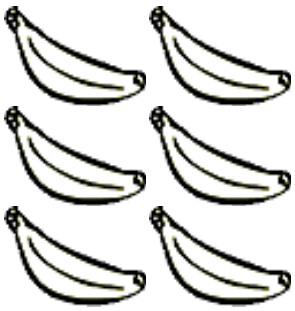

How many?

_____

_____

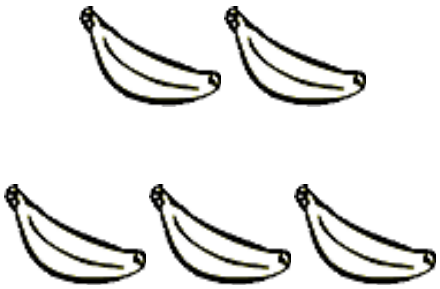

How many?

_____

_____

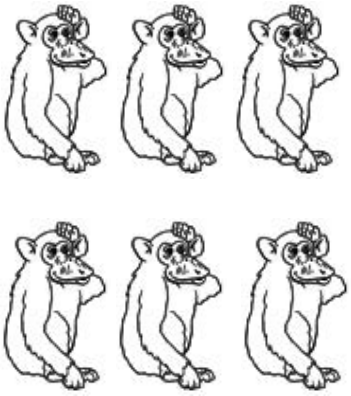

How many?

_____

_____

Copyright ©2009 T. Smith Publishing. All rights reserved.

Graphics ©2009 JupiterImages Corp